مهارات رياضية

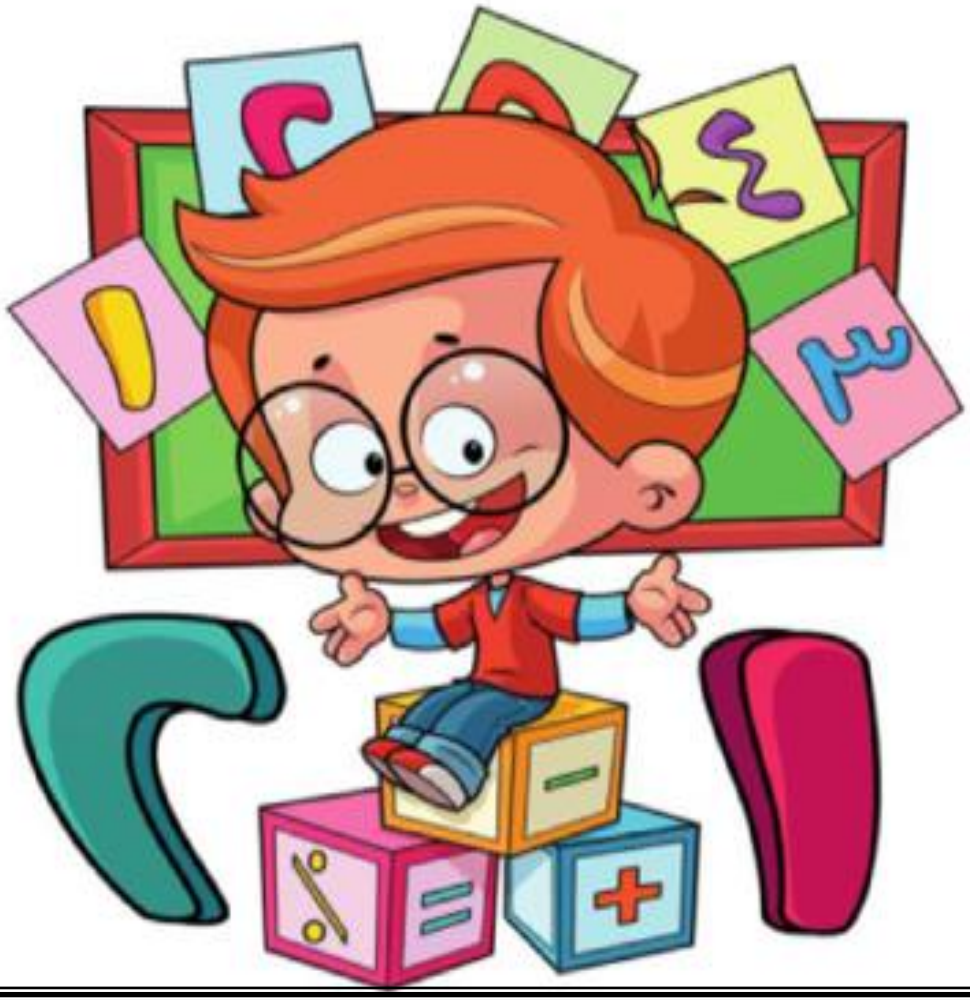

اسم الطفل:------ ----------

الفصـــل:----------

اعداد/ أميرة طنطاوى

تتبع الخطوط

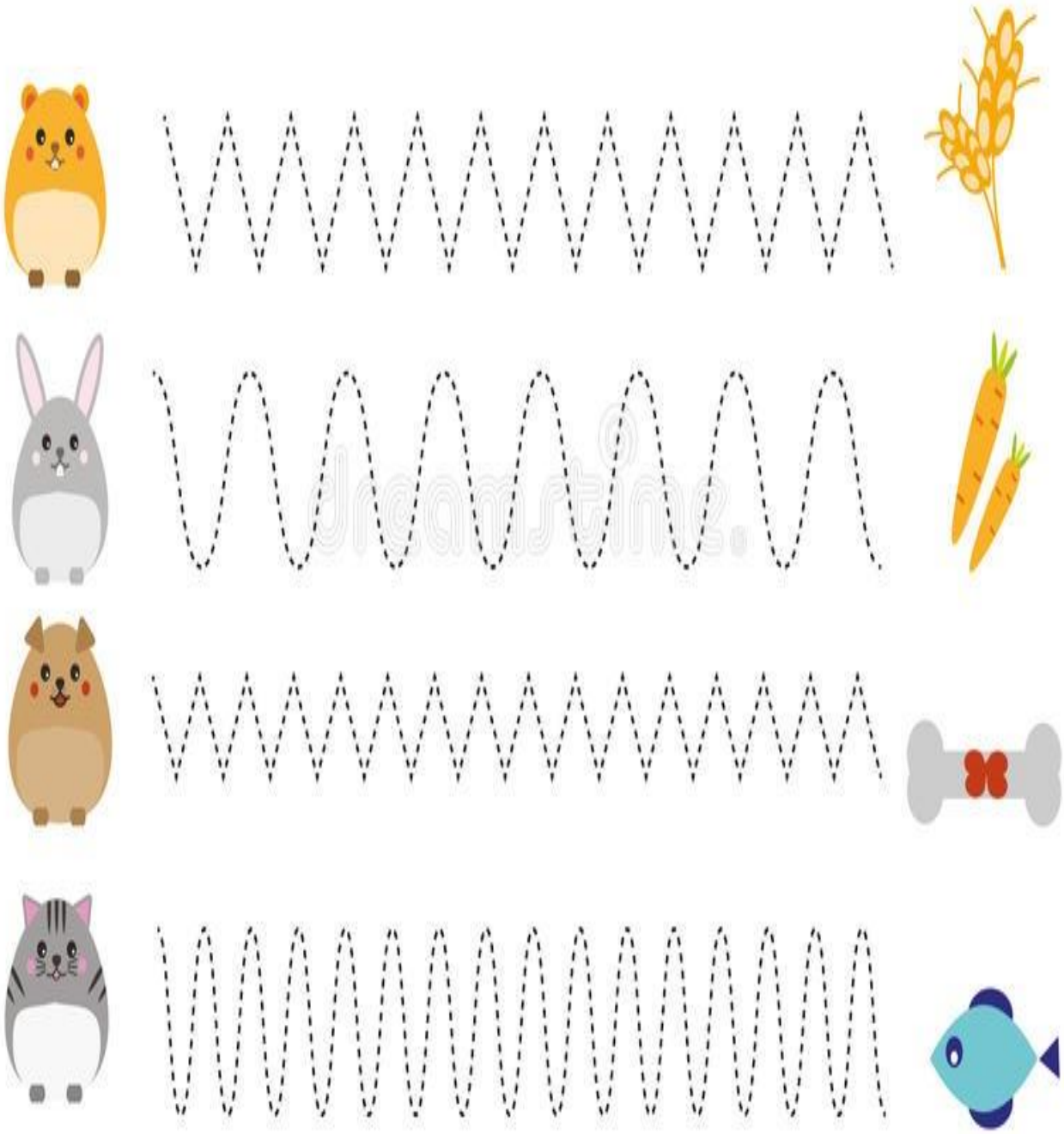

اعداد/ أميرة طنطاوى

الخطوط

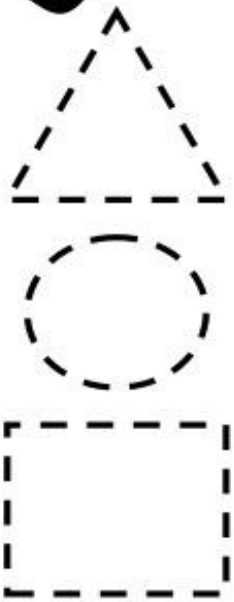

1

اعداد/ أميرة طنطاوى

*ارسم بقلمك على الاشكال

اعداد/ أميرة طنطاوى

*ارسم بقلمك على الاشكال

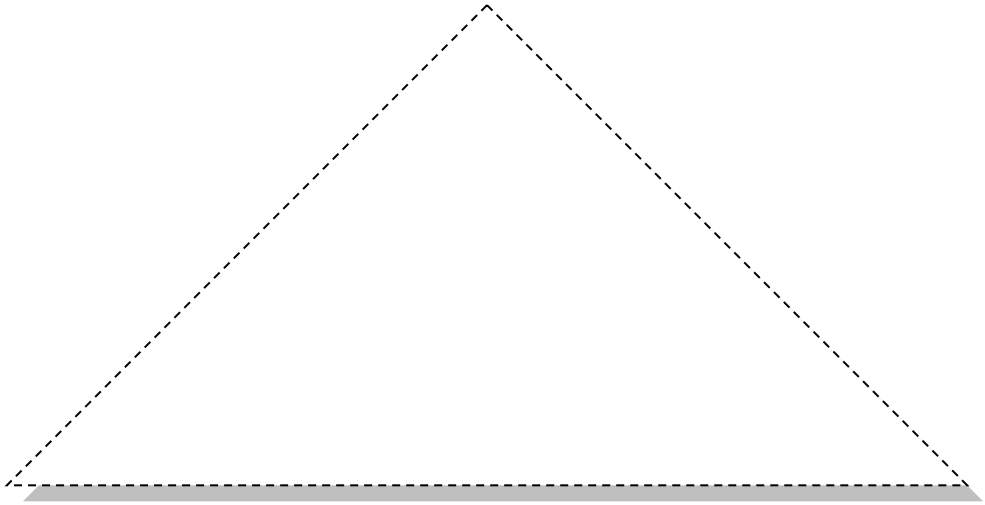

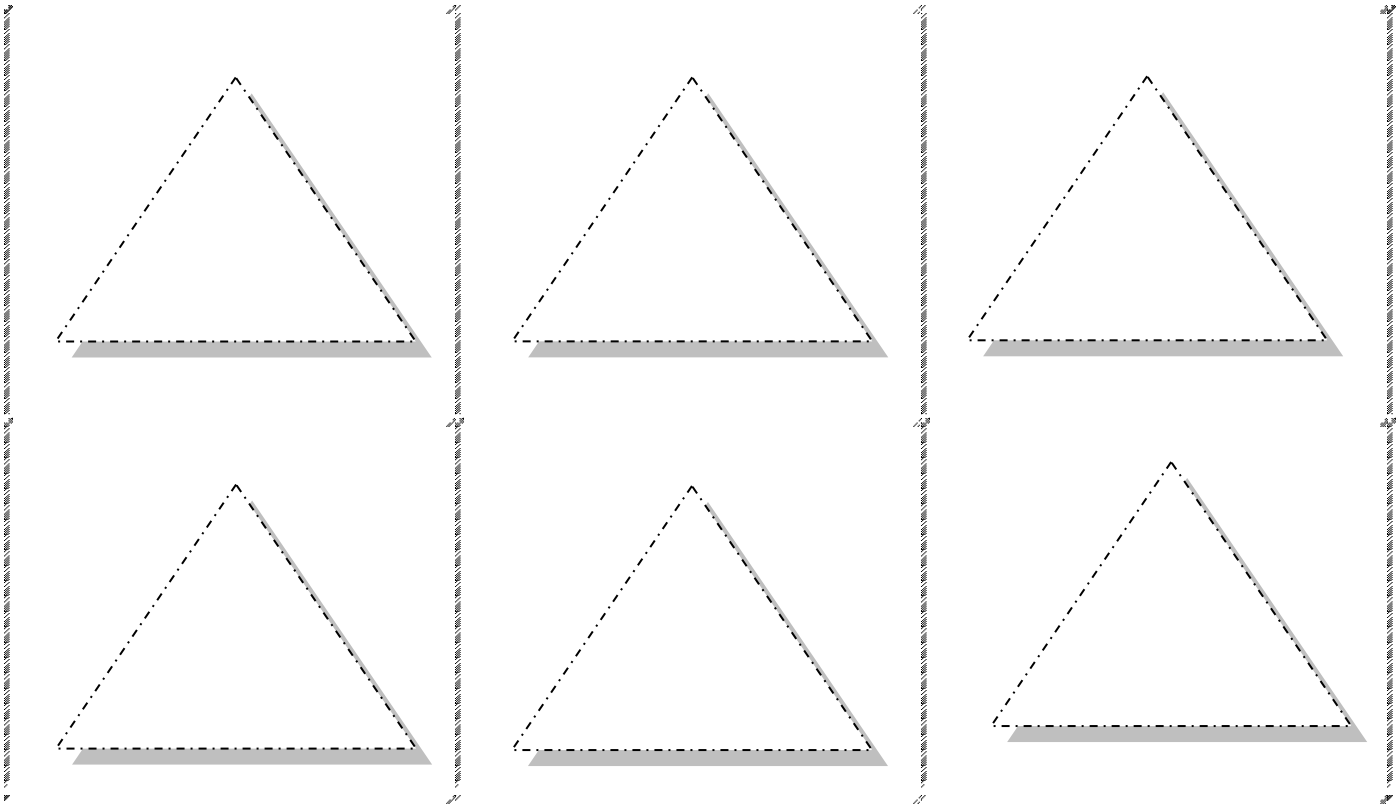

اعداد/ أميرة طنطاوى

*ارسم بقلمك على الاشكال

اعداد/ أميرة طنطاوى

*ارسم بقلمك على الاشكال المنقطة:

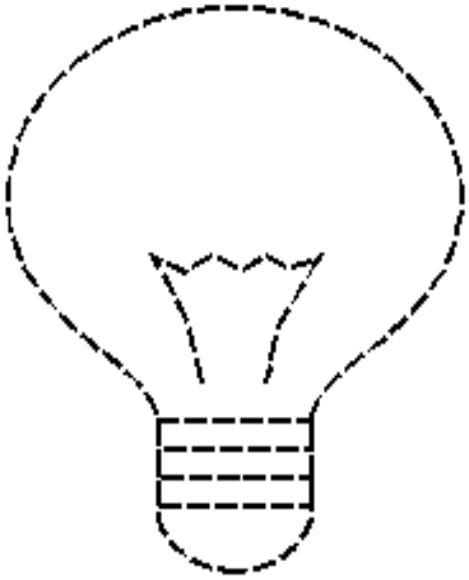

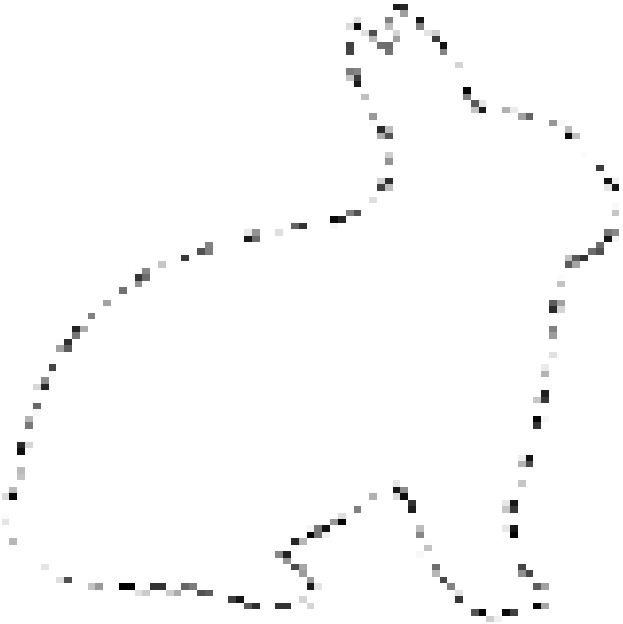

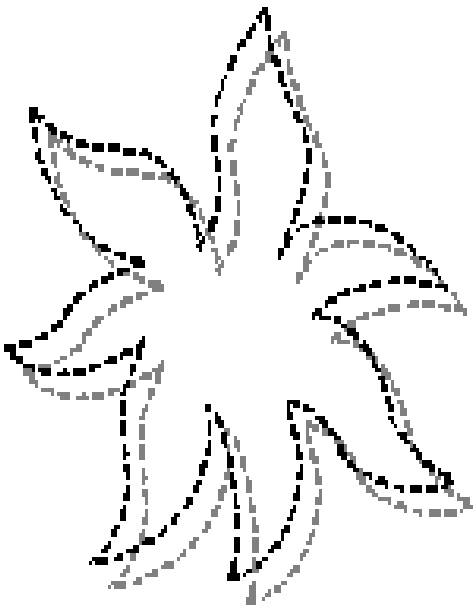

اعداد/ أميرة طنطاوى

*ارسم بقلمك على الاشكال المنقطة:

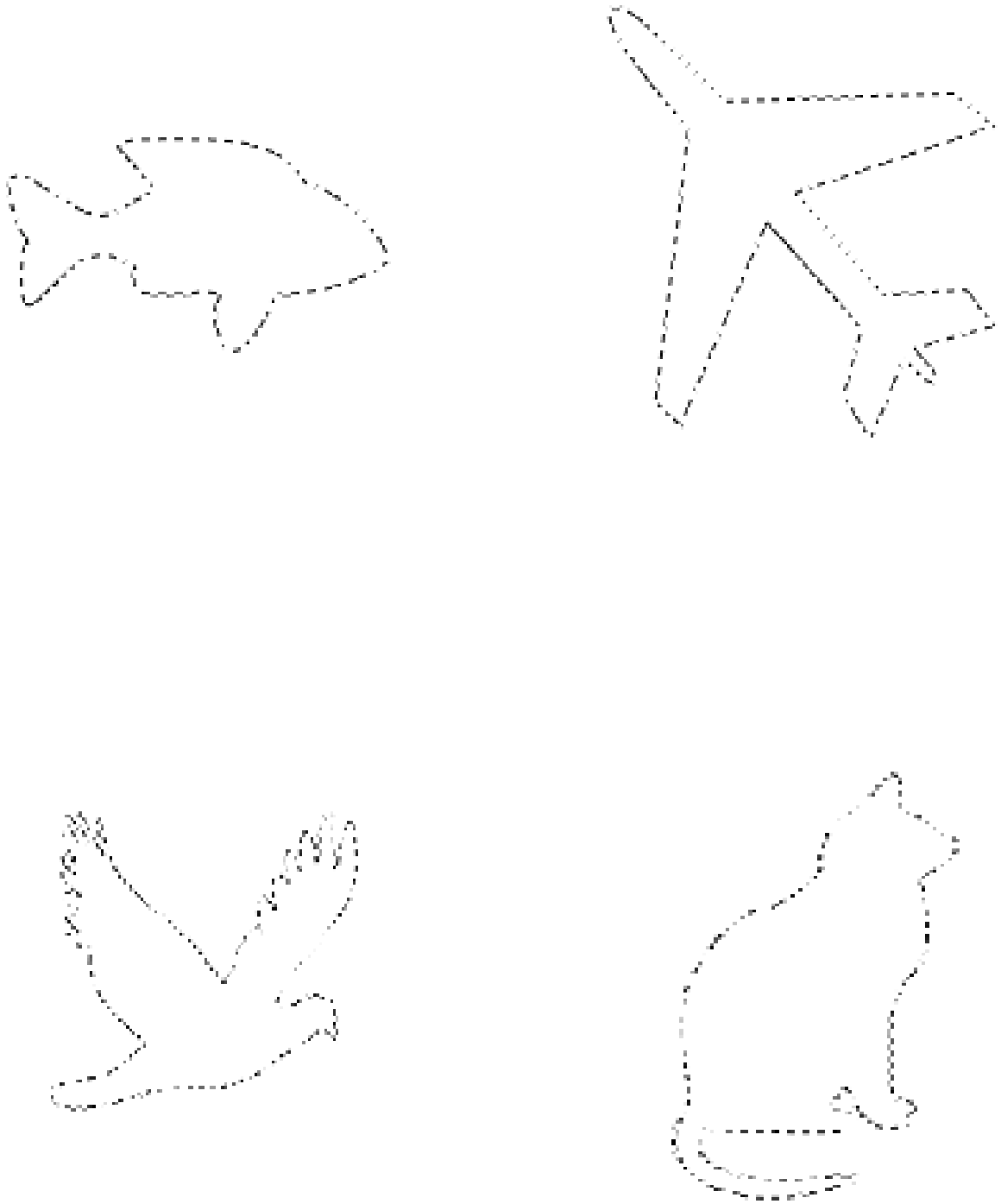

اعداد/ أميرة طنطاوى

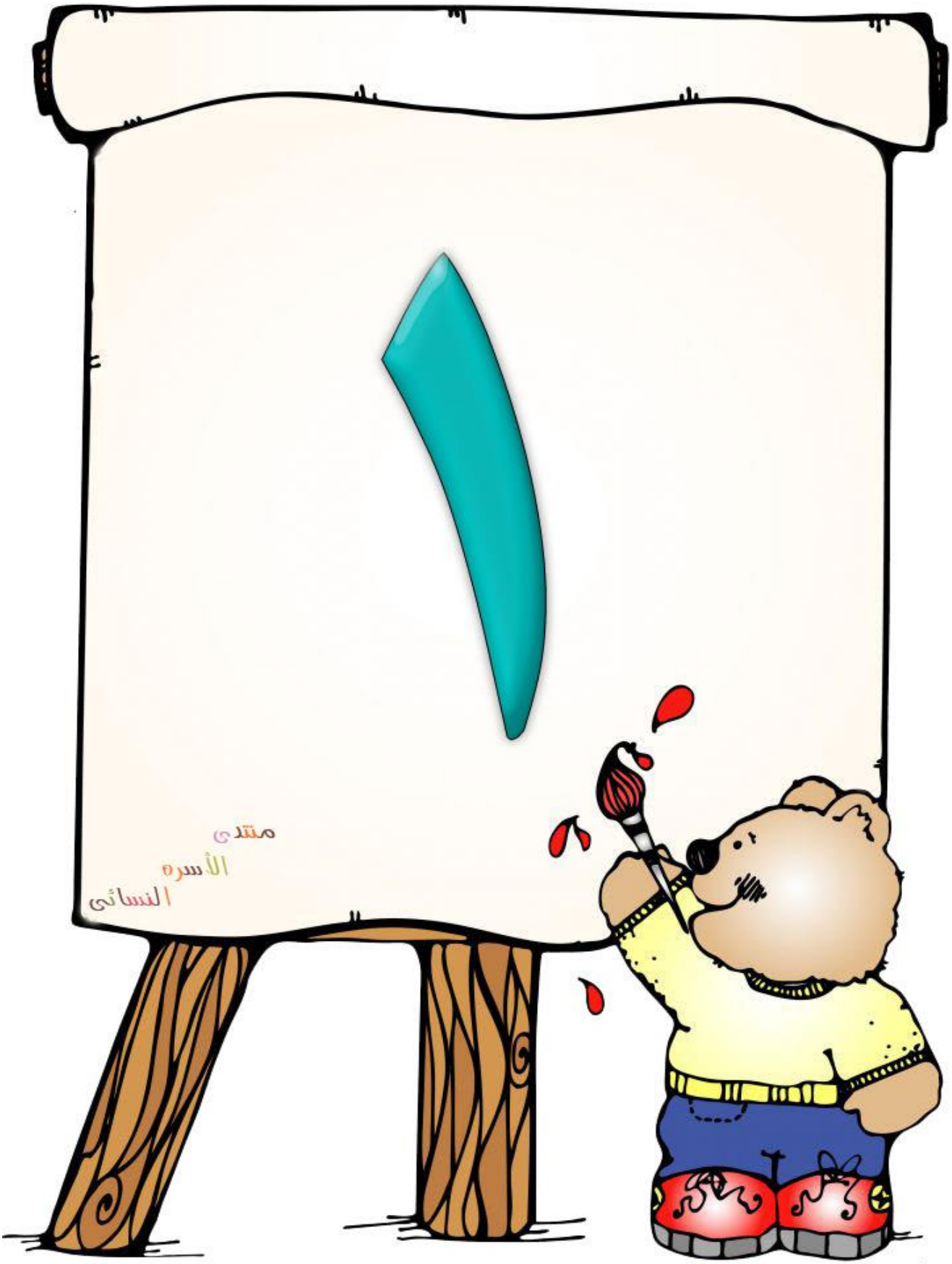
منتدى
الأسرة
النسائى

*رقم (١):

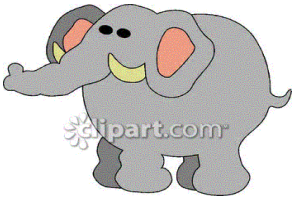

١	١	١

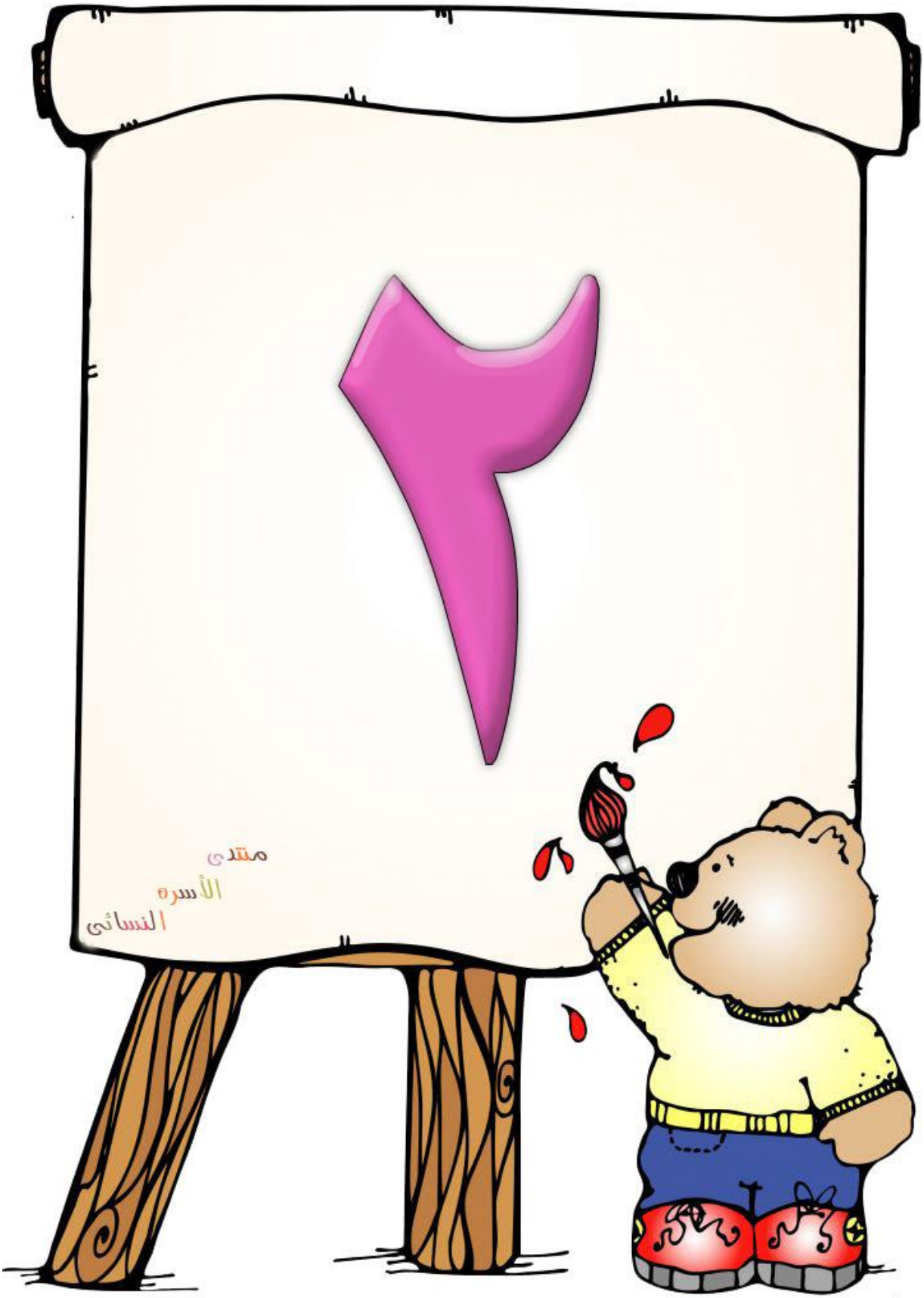
٢
منتدى
الأسره
النسائى

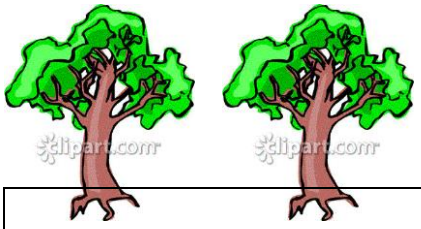

*رقم (٢):

٢	٢	٢

اعداد/ أميرة طنطاوى

مراجعة على رقم ١ ، ٢

١	٢

اعداد/ أميرة طنطاوى

((تدريب))

*وصل:

٢

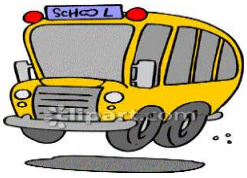

١

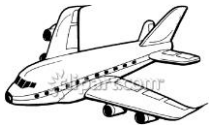

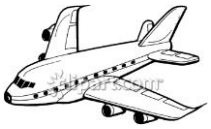

* اكتب الرقم الدال على الصورة:

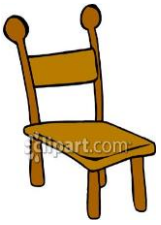

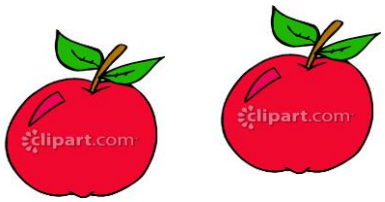

اعداد/ أميرة طنطاوى

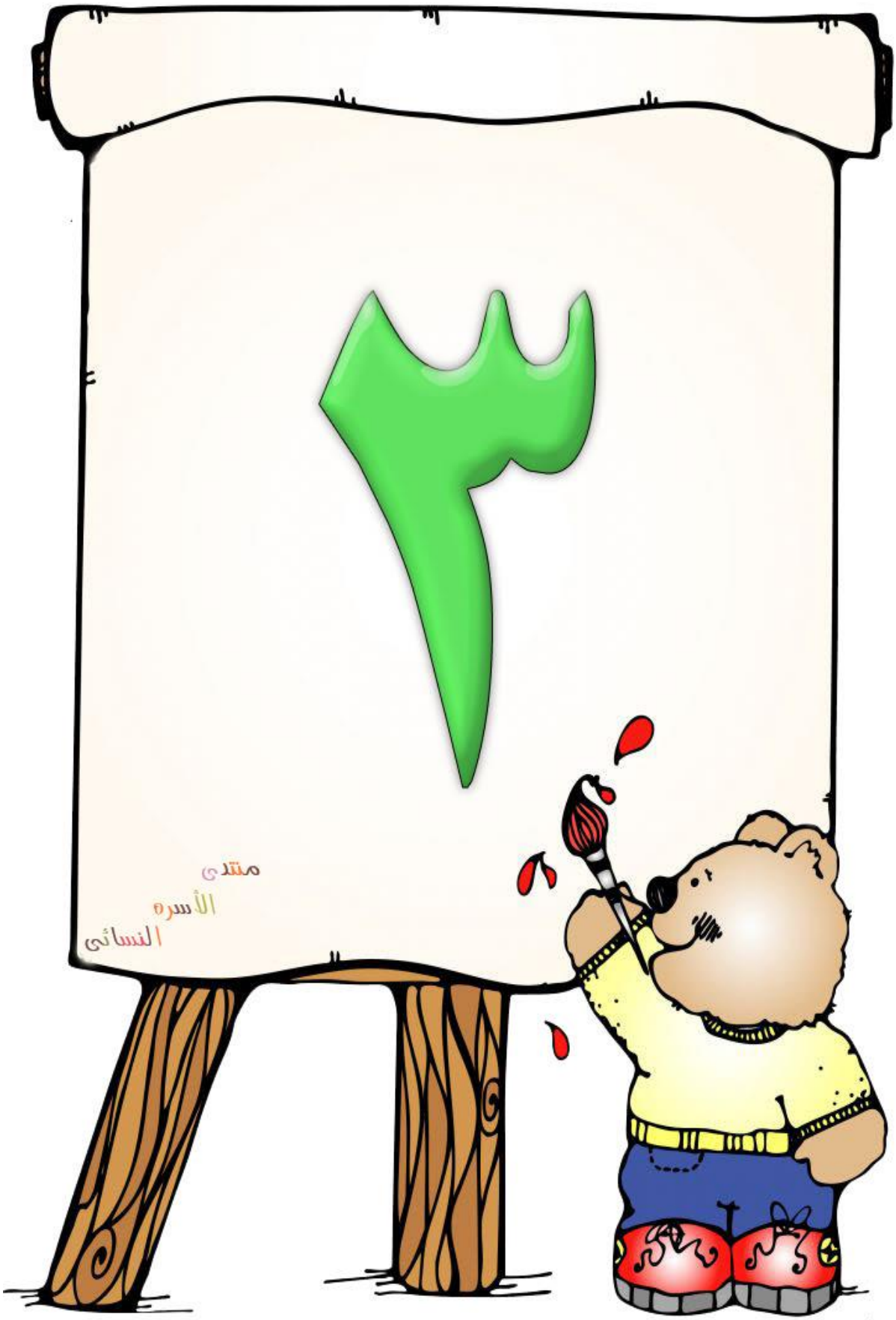

اعداد/ أميرة طنطاوى

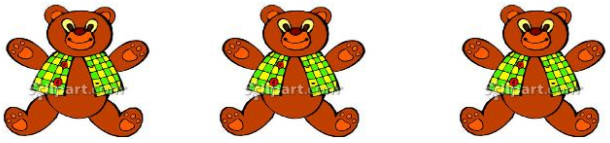

*رقم (٣):

٣	٣	٣

اعداد/ أميرة طنطاوى

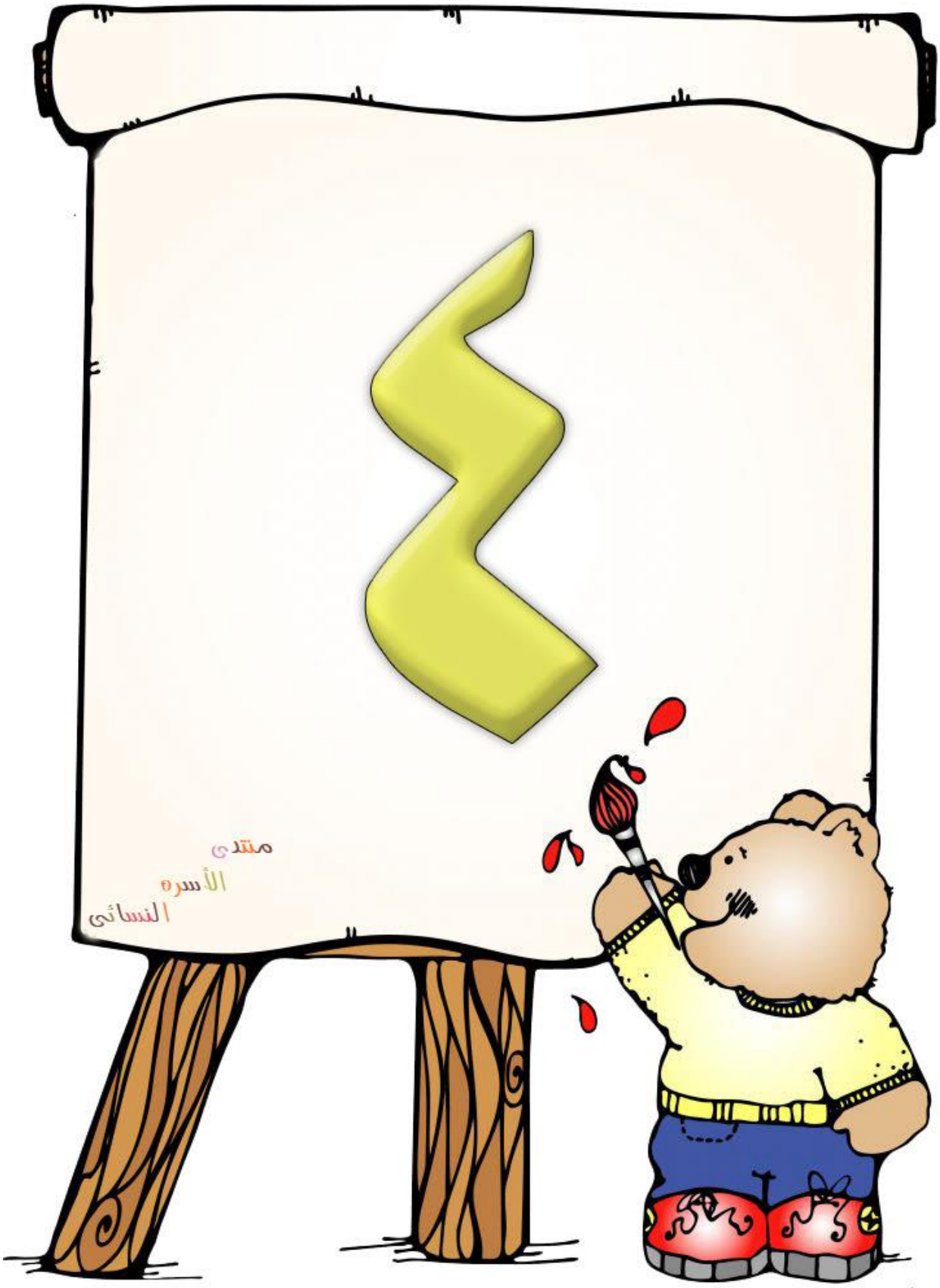
منتدى
الأسره
النسائى

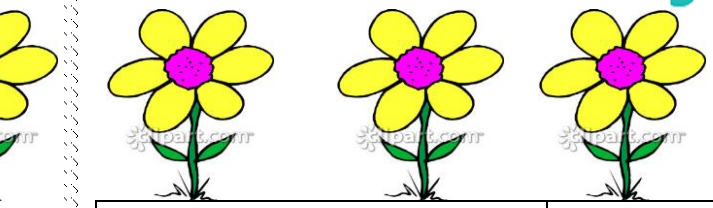

*رقم (٤):

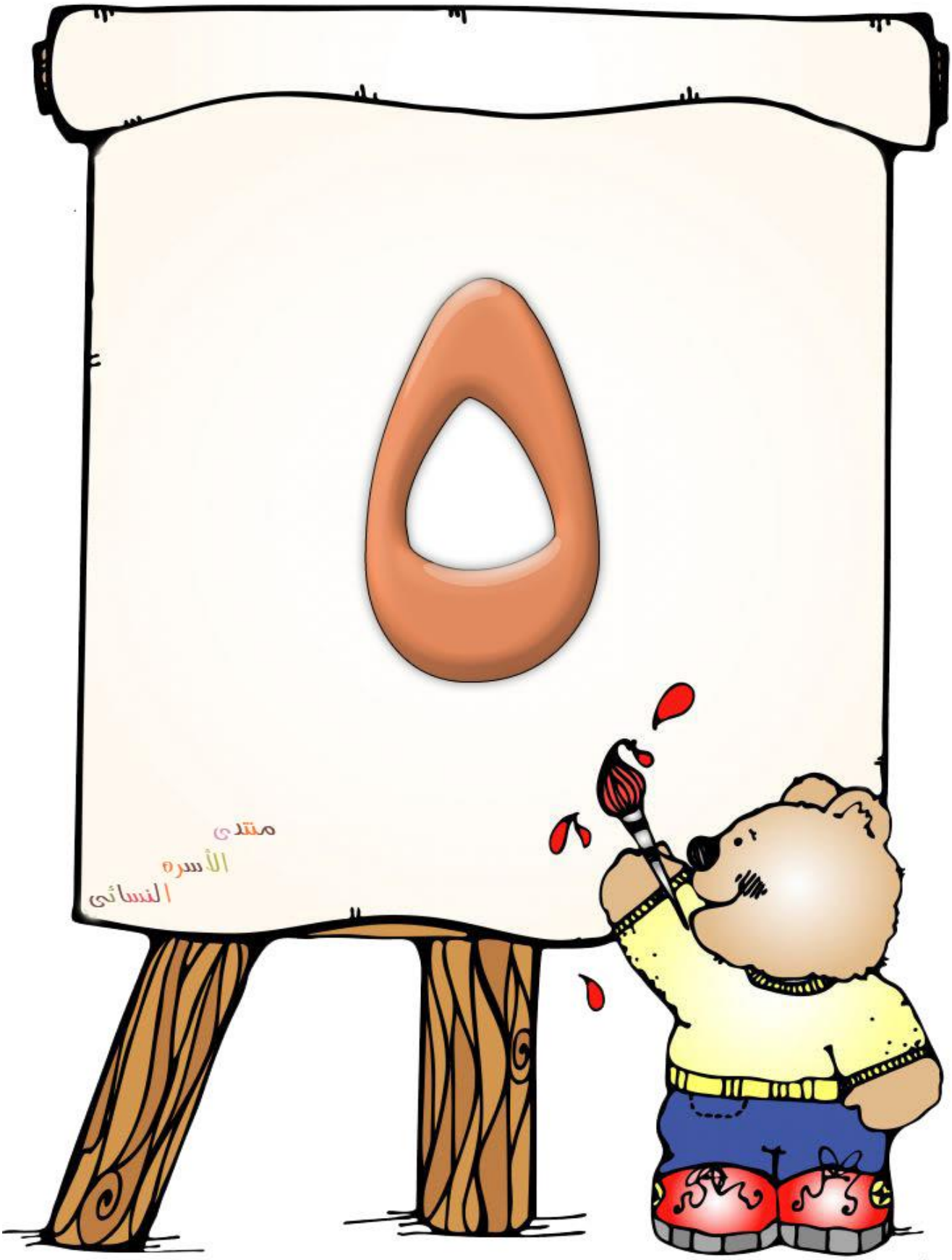

٤	٤	٤

اعداد/ أميرة طنطاوى

اعداد/ أميرة طنطاوى

*رقم (٥):

٥	٥	٥

اعداد/ أميرة طنطاوى

مراجعة على رقم ٣ ، ٤ ، ٥

٣	٤	٥

اعداد/ أميرة طنطاوى

((تدريب))

*وصل:

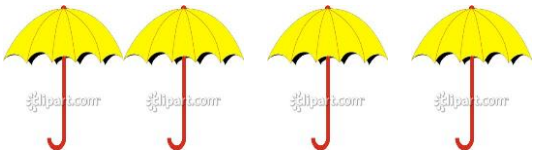

٣

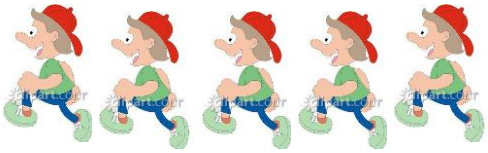

٤

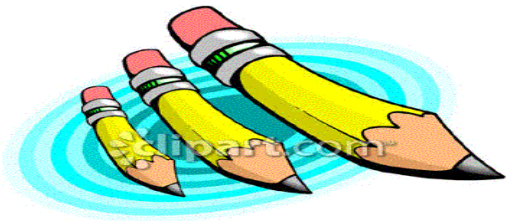

٥

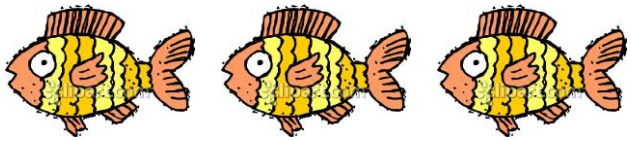

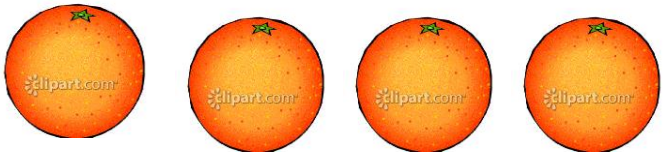

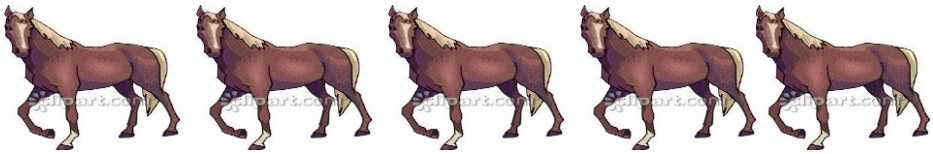

* اكتب الرقم الدال على الصورة:

اعداد/ أميرة طنطاوى

((تدريب من رقم ١ إلى ٥))

*عد ووصل بالرقم المناسب:

٥ 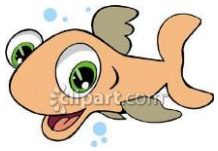

٢ 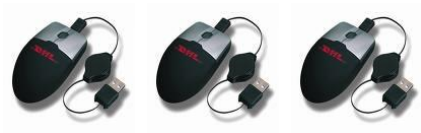

٤ 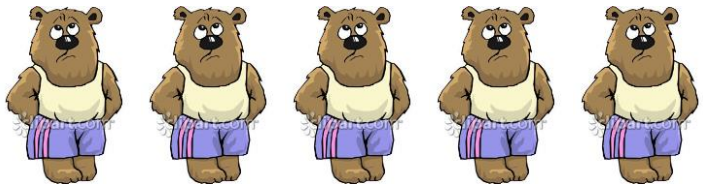

٣ 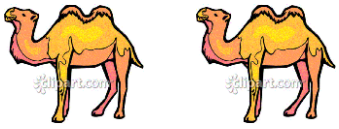

١ 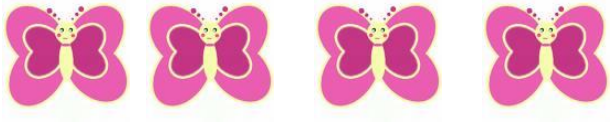

*أكمل:

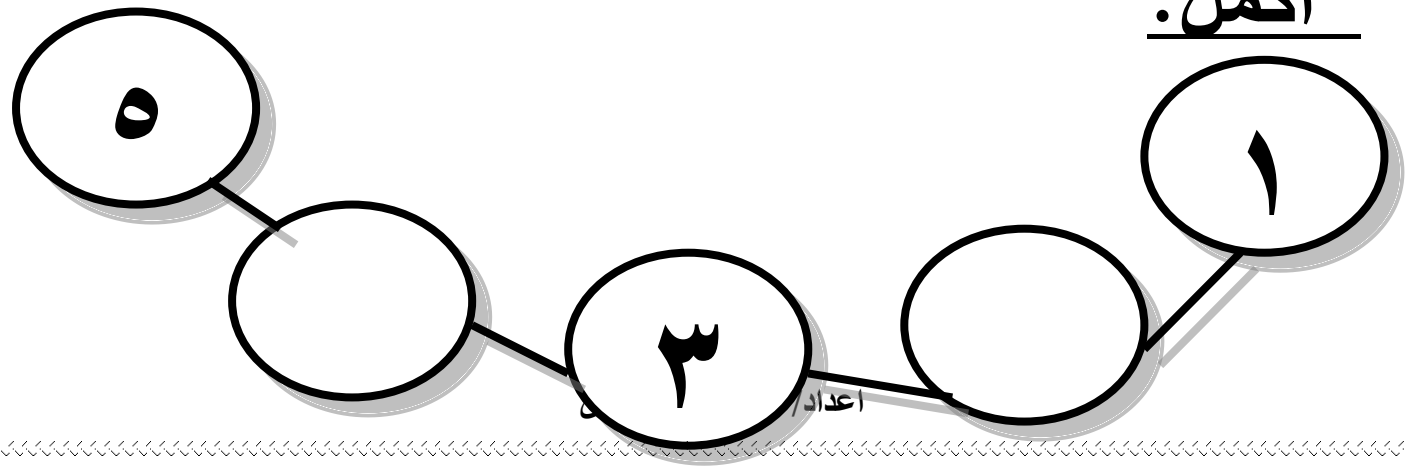

*اختارالرقم المناسب من بين الأقواس:

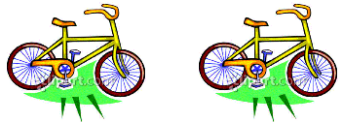

*(١-٢-٥)

*(٣-٢-٤)

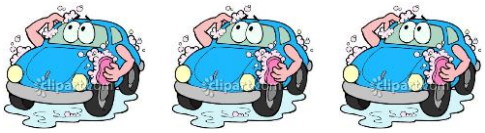

*(٣-٤-٥)

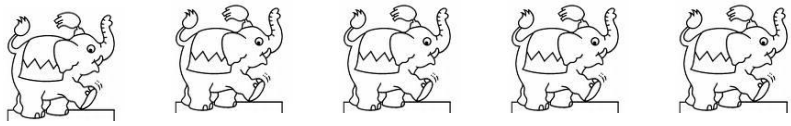

*(٤-٣-٥)

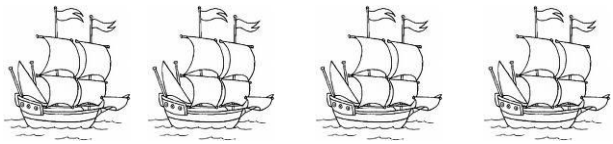

*(١-٣-٥)

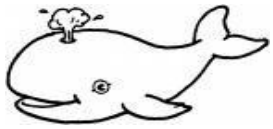

*(٢-٤-٣)

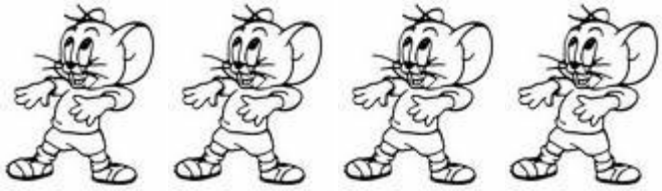

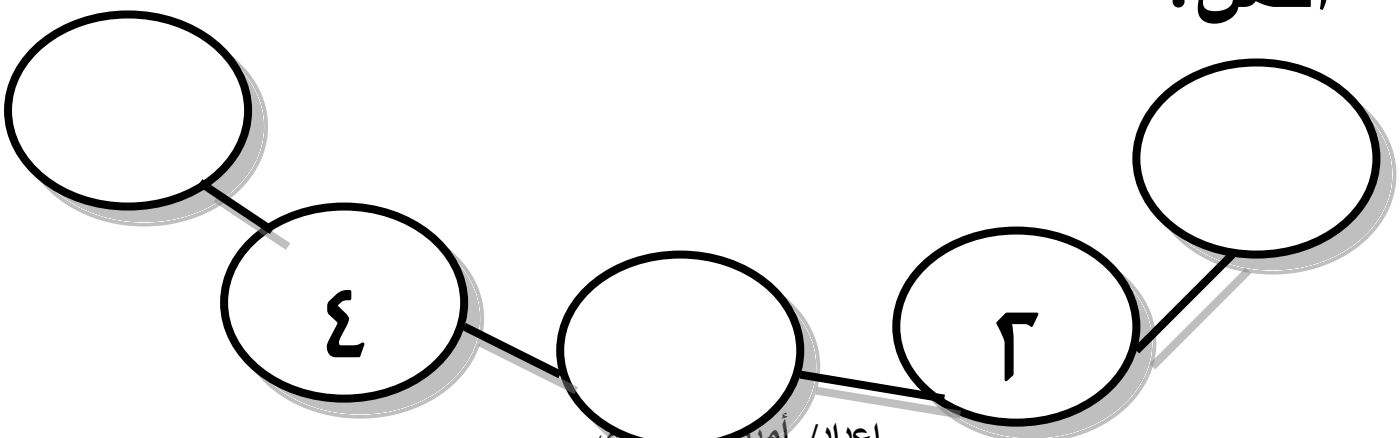

*أكمل:

*عد وأكتب الرقم المناسب:

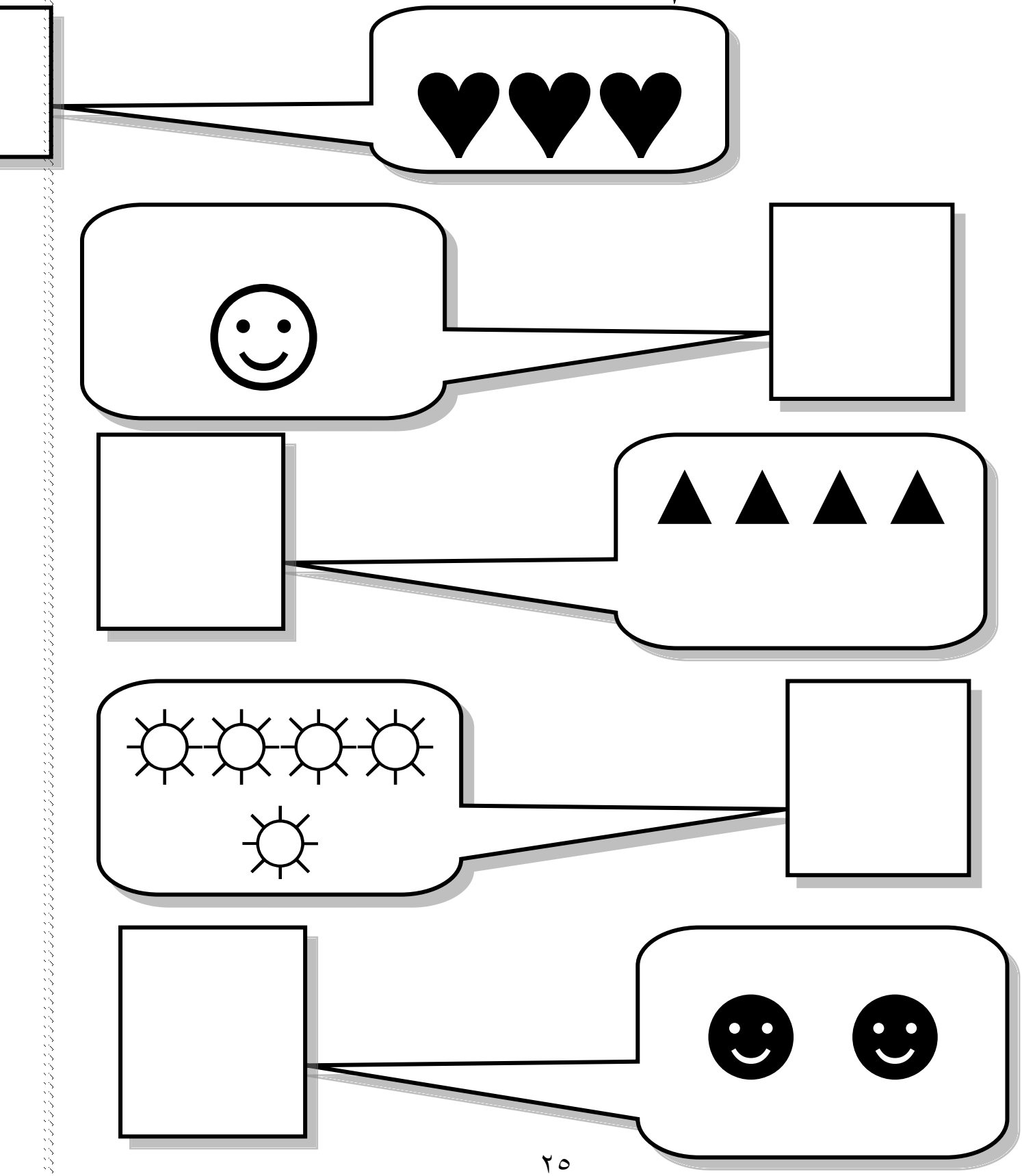

اعداد/ أميرة طنطاوى

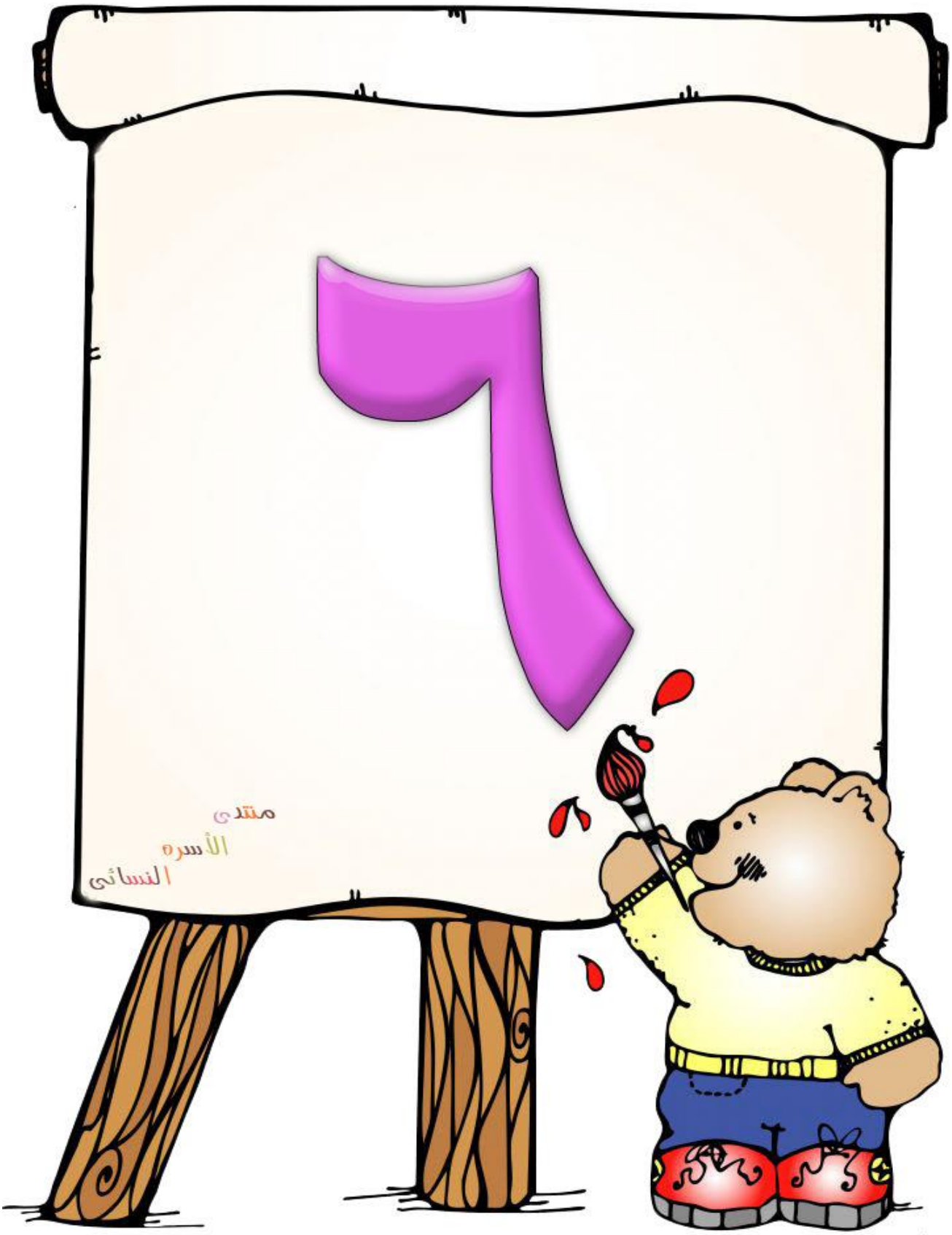

اعداد/ أميرة طنطاوى

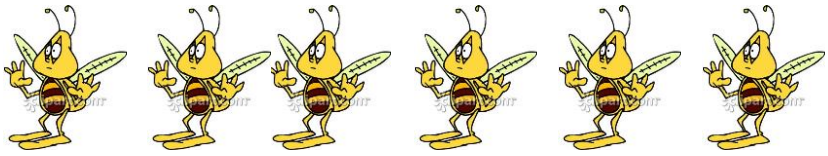

*رقم (٦):

٦	٦	٦

اعداد/ أميرة طنطاوى

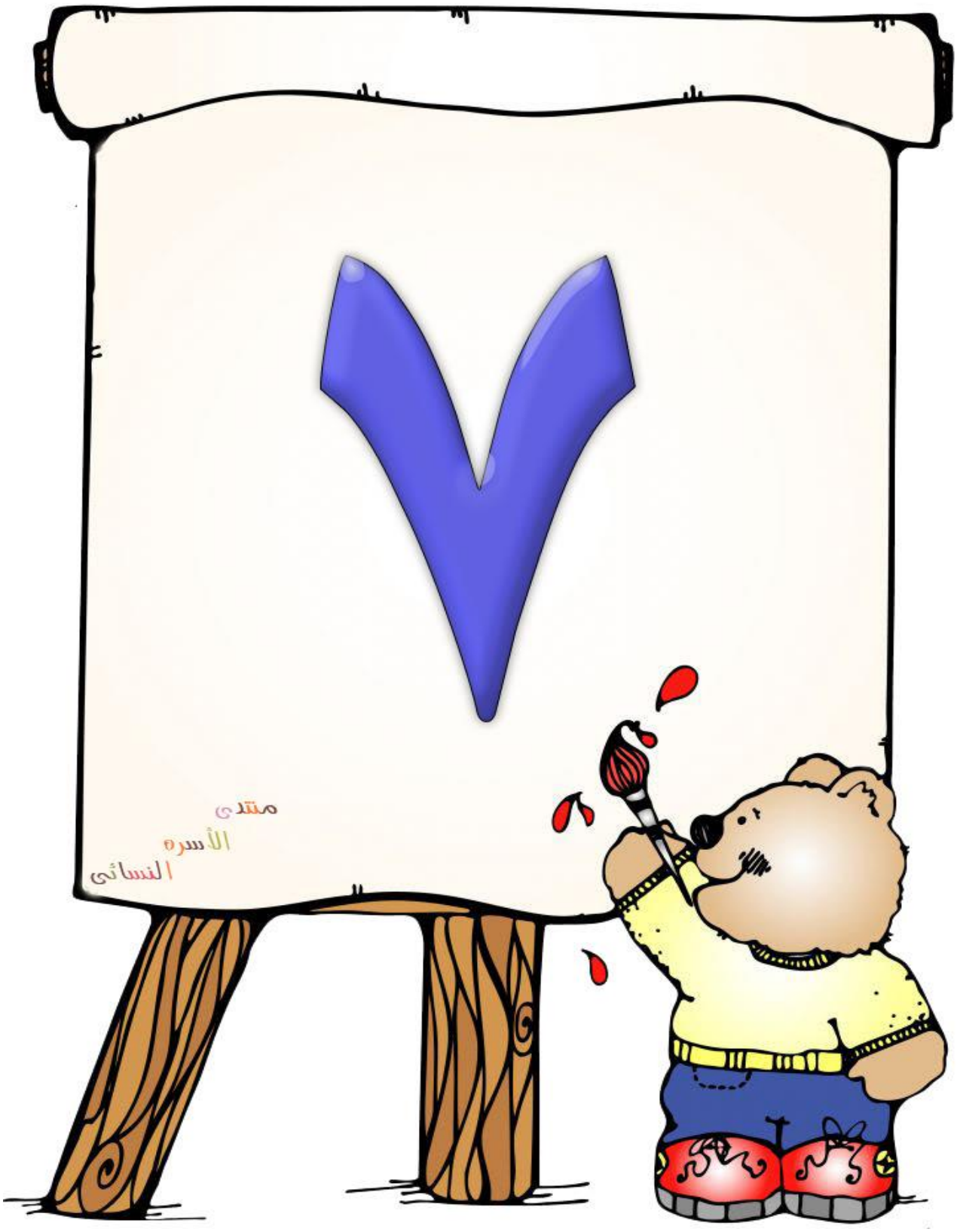
منتدى
الأسره
النسائى

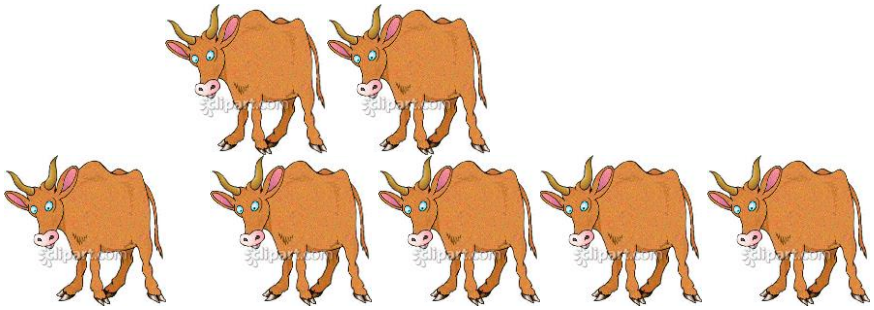

*رقم (٧):

٧	٧	٧

اعداد/ أميرة طنطاوى

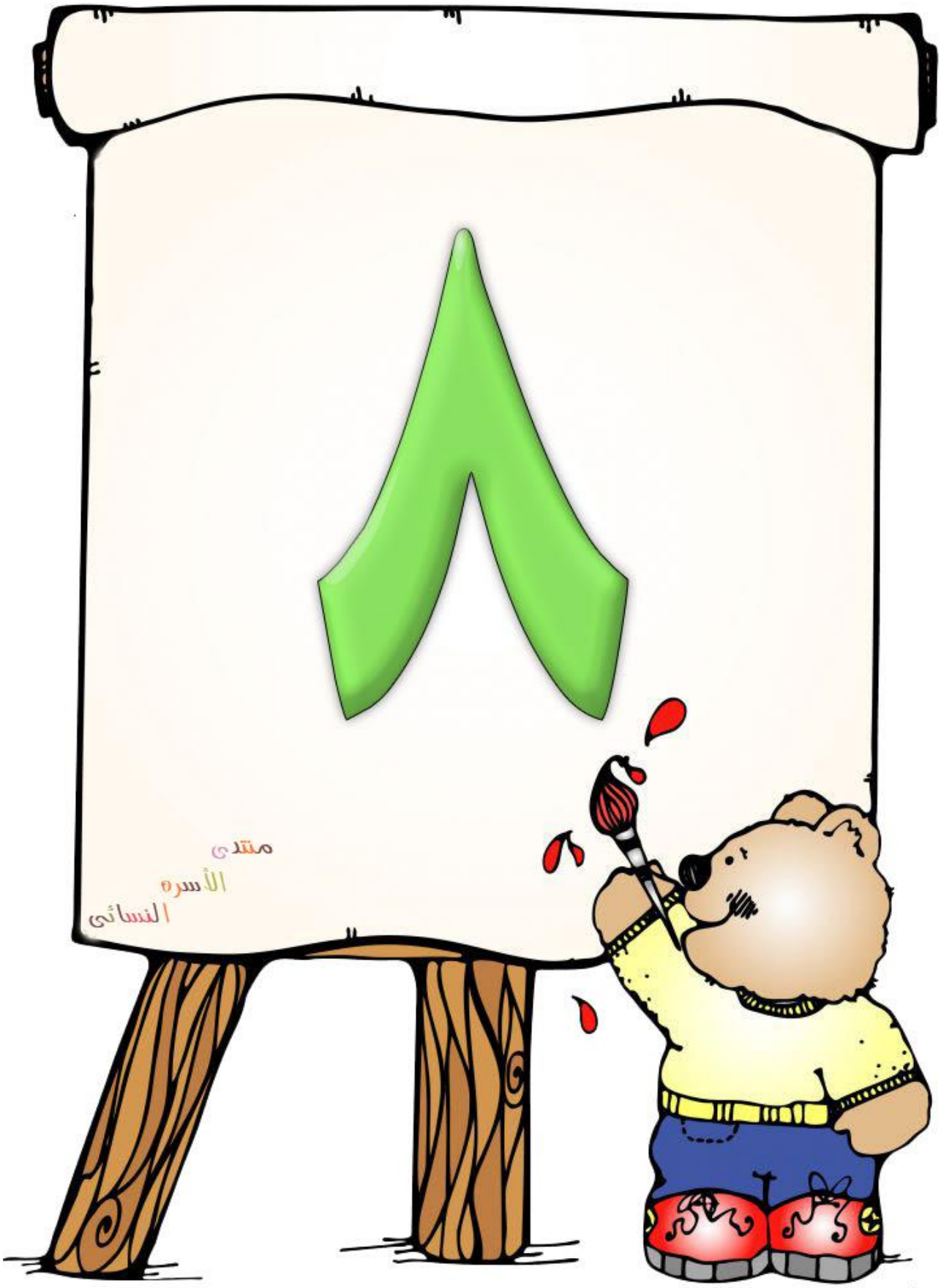

اعداد/ أميرة طنطاوى

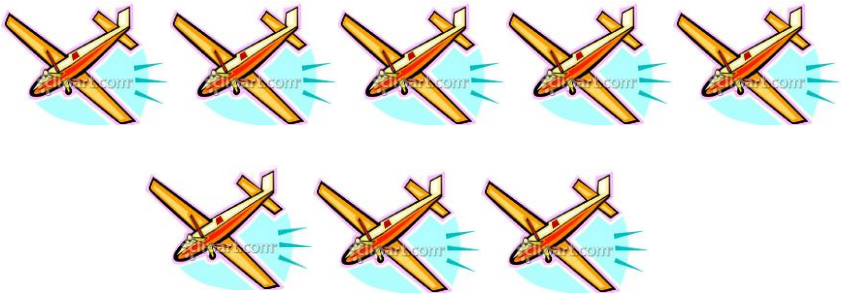

*رقم (٨):

٨	٨	٨

اعداد/ أميرة طنطاوى

((تدريب))

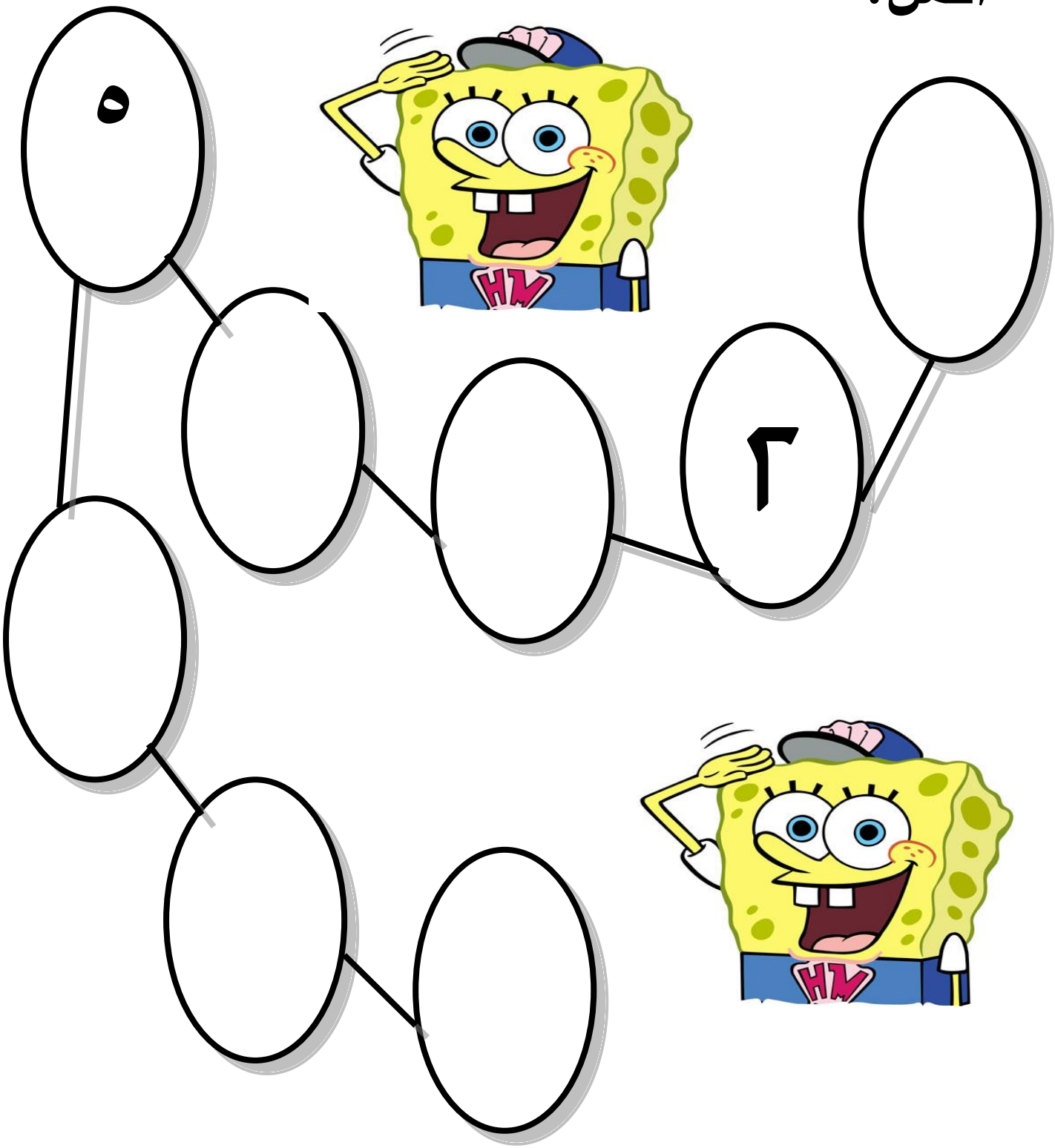

*أكمل:

اعداد/ أميرة طنطاوى

((تدريب))

*أكمل:

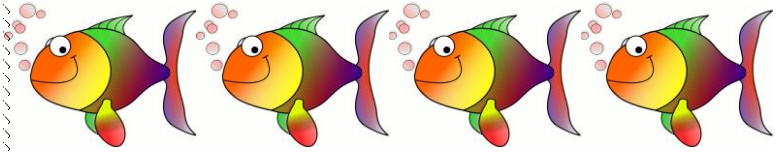

٥

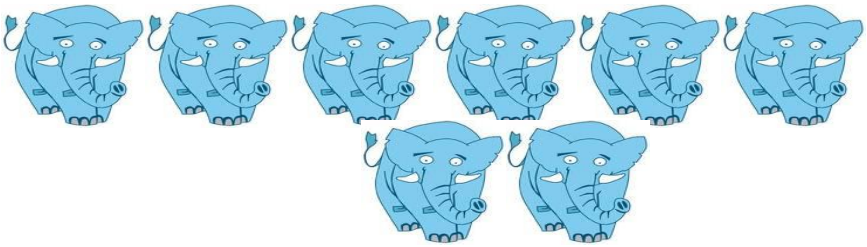

٧

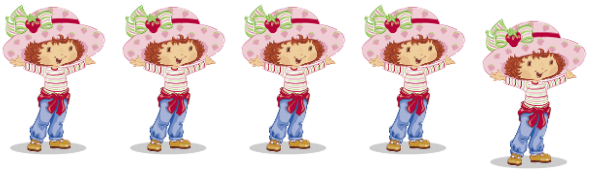

٣

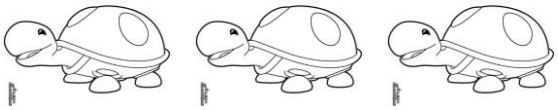

٤

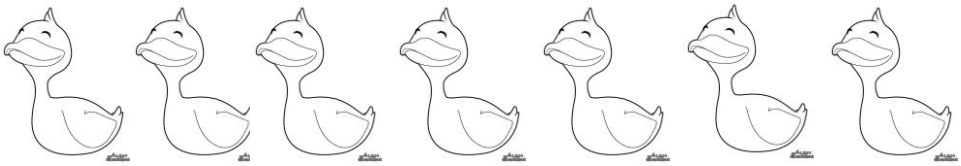

٨

اعداد/ أميرة طنطاوى

((تدريب))

*أكتب العدد المناسب:

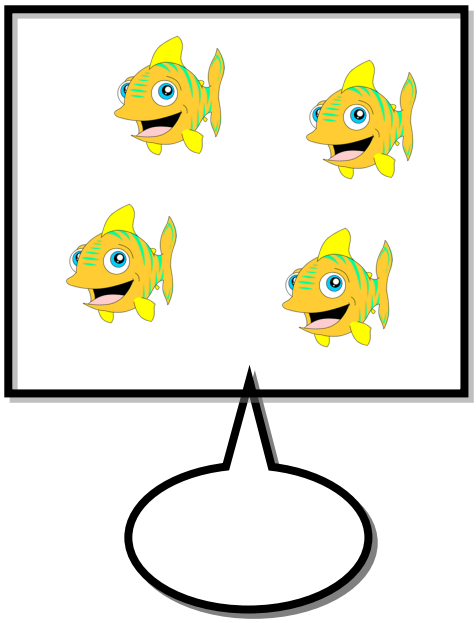

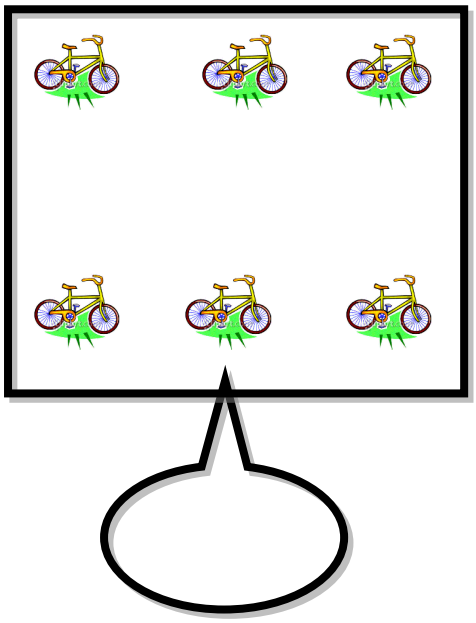

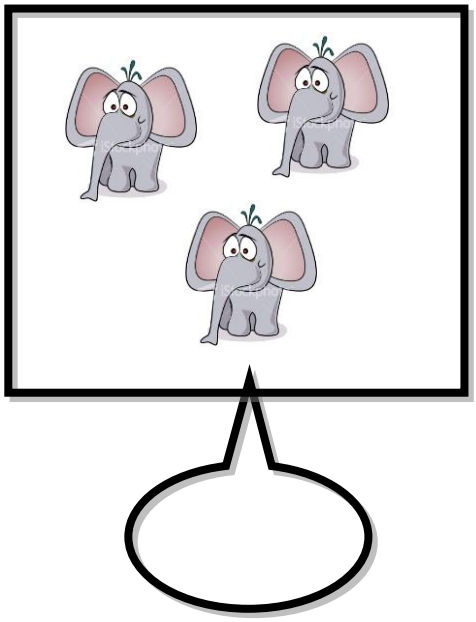

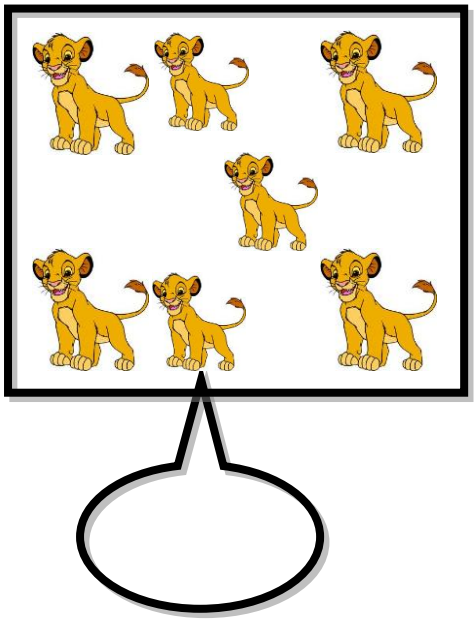

اعداد/ أميرة طنطاوى

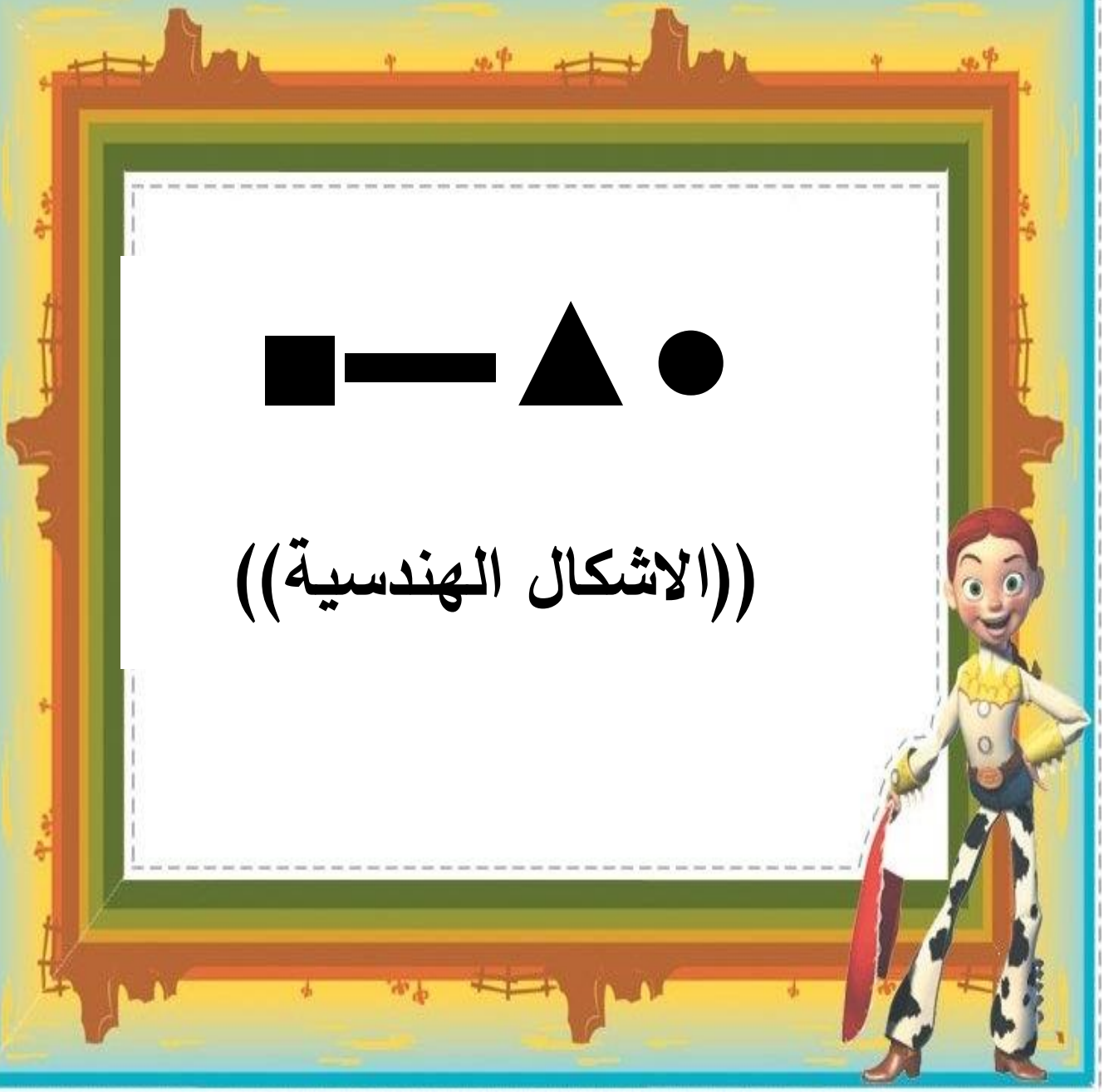

((الاشكال الهندسية))

اعداد/ أميرة طنطاوى

((الـدائـرة))

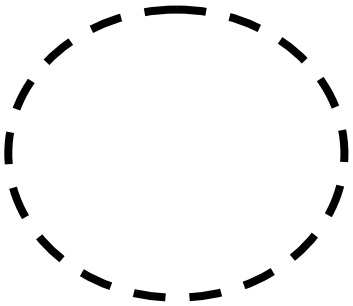

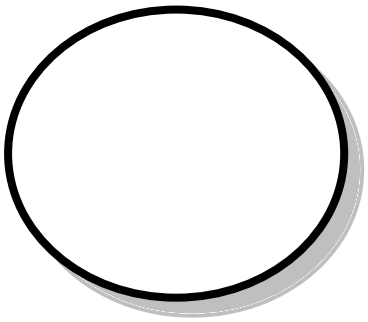

*أكمل:

*ضع دائرة حول كل ما هو يشبه الدائرة:

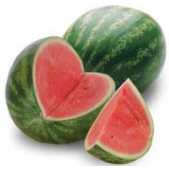

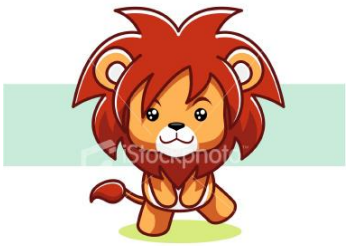

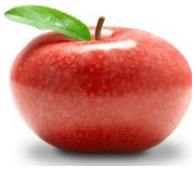

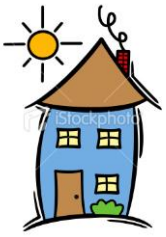

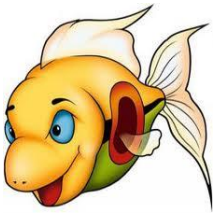

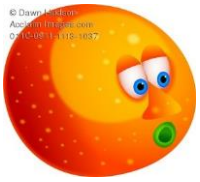

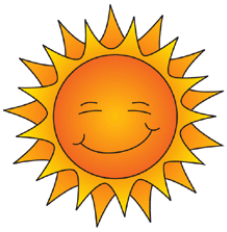

اعداد/ أميرة طنطاوى

((المثلـث))

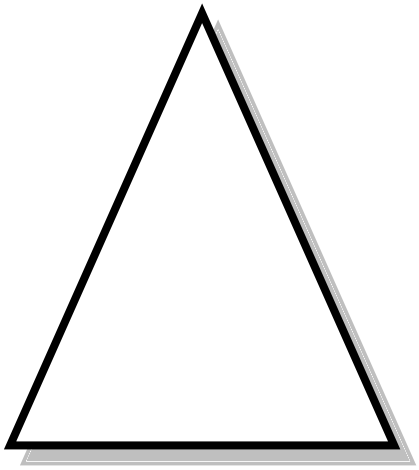

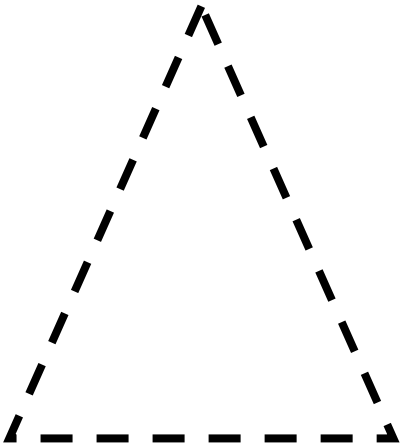

*أكمل:

*ضع دائرة حول كل ما هو يشبه المثلث:

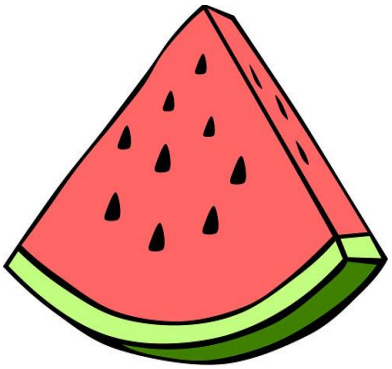

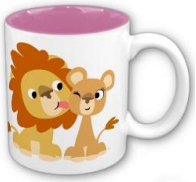

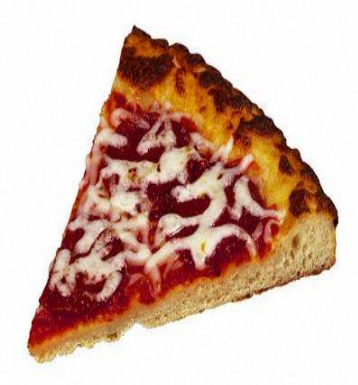

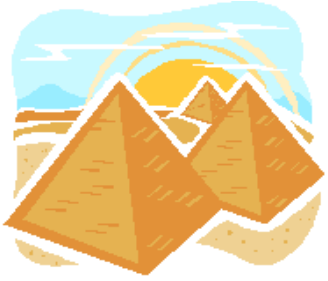

اعداد/ أميرة طنطاوى

((المستطيل))

*أكمل:

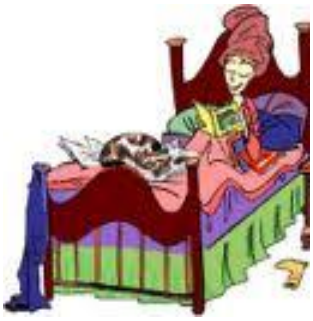

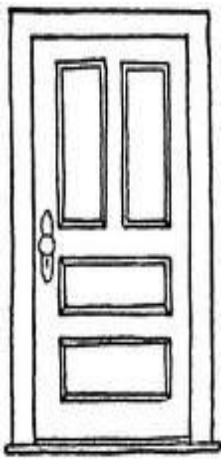

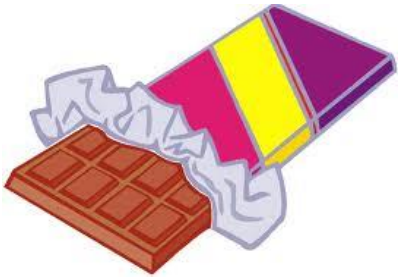

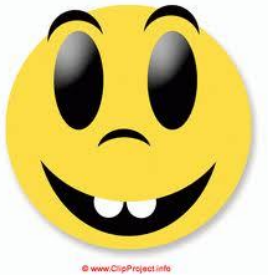

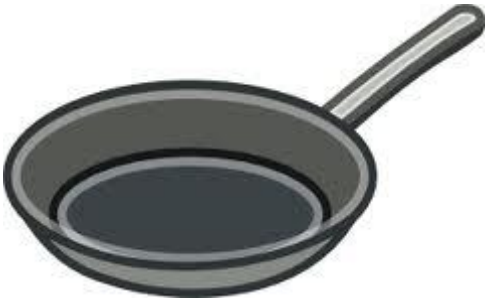

*ضع دائرة حول كل ما هو يشبه المستطيل:

اعداد/ أميرة طنطاوى

((المربع))

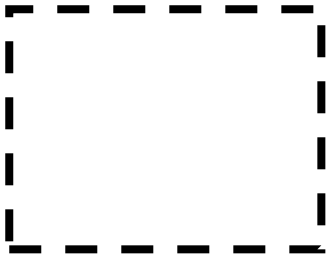

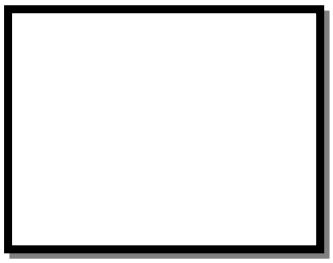

*أكمل:

*ضع دائرة حول كل ما هو يشبه المربع:

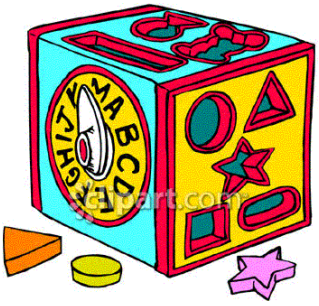

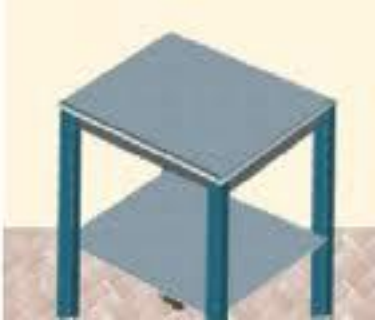

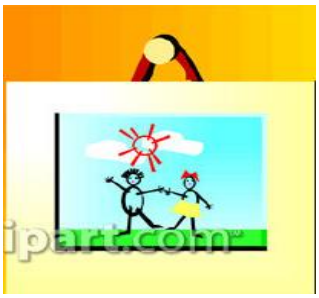

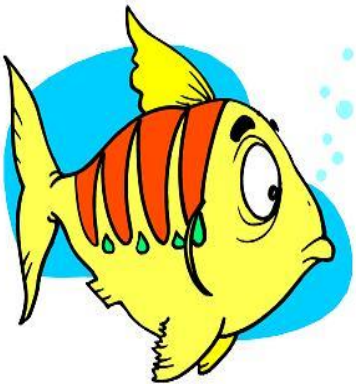

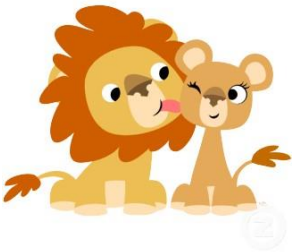

اعداد/ أميرة طنطاوى

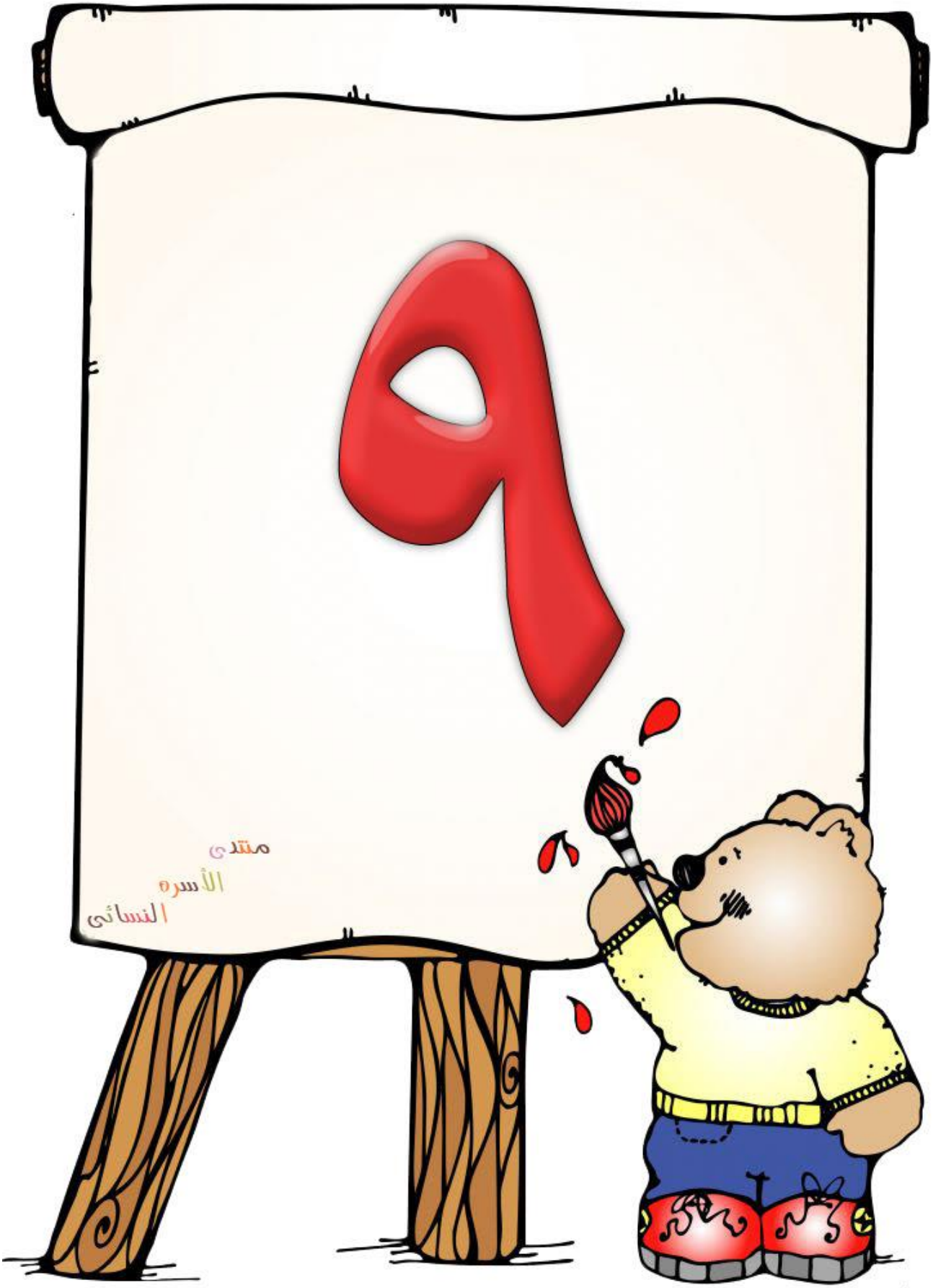

اعداد/ أميرة طنطاوى

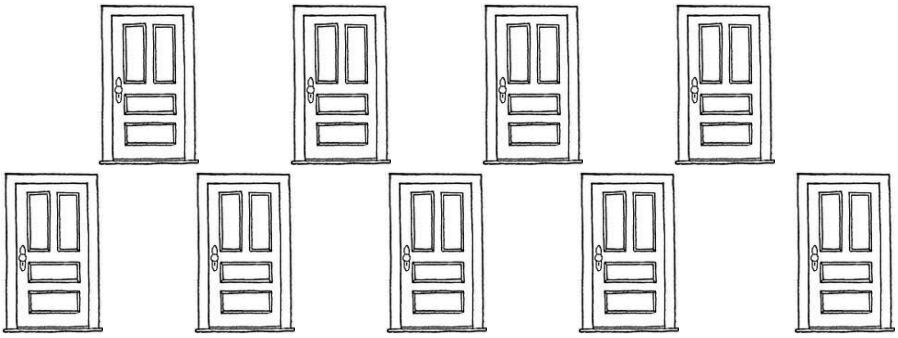

*رقم (٩):

٩	٩	٩

اعداد/ أميرة طنطاوى

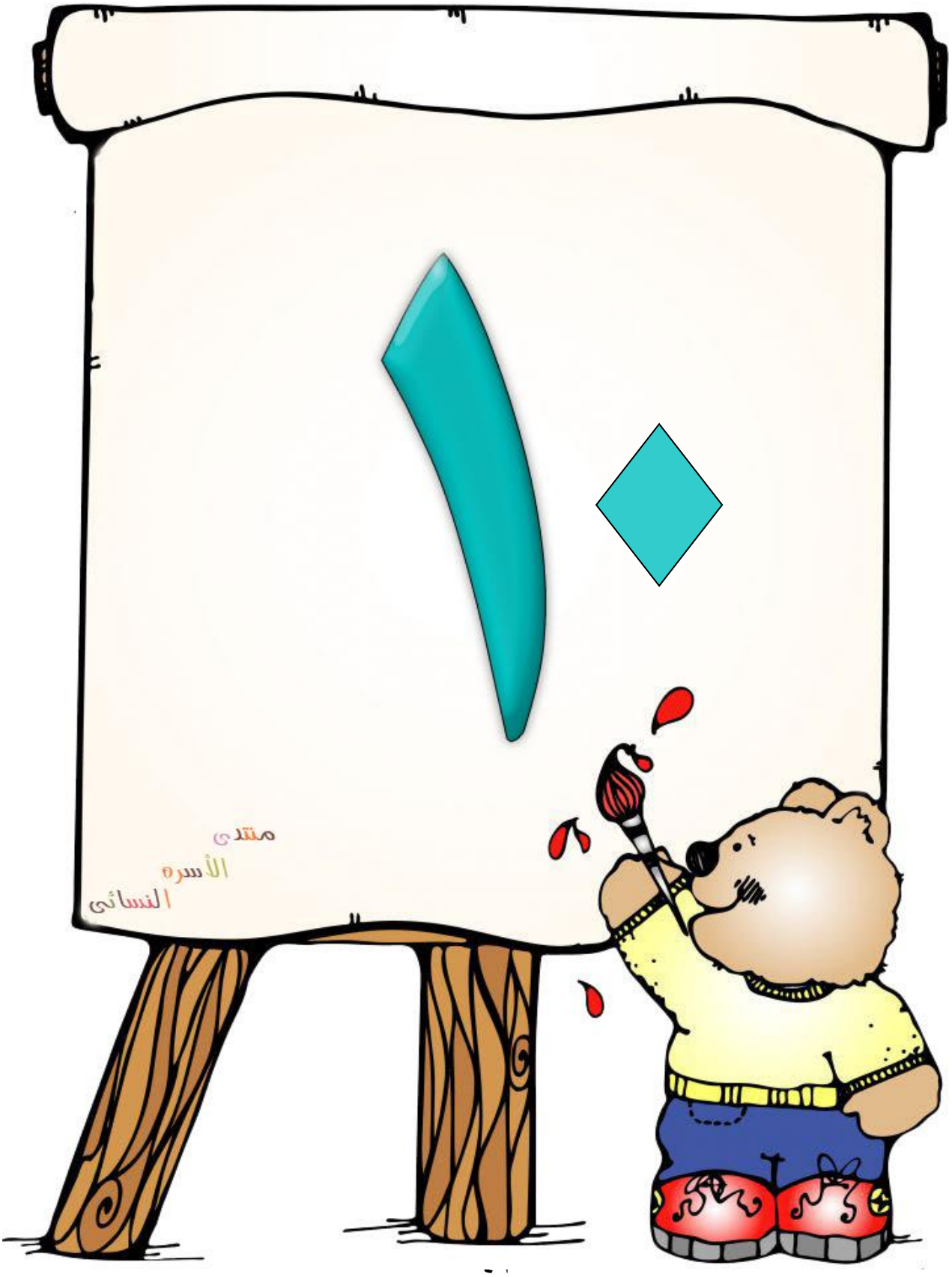

اعداد/ أميرة طنطاوى

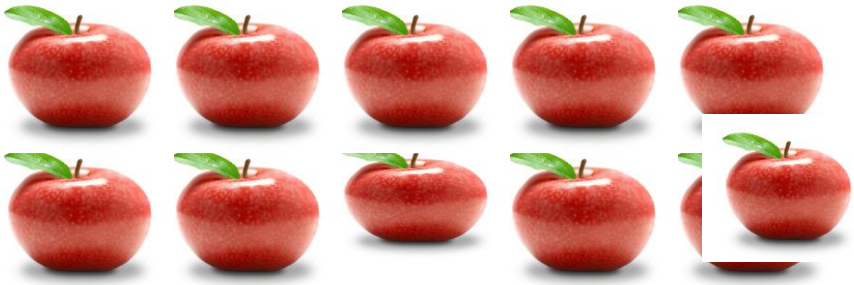

*رقم (١٠):

١٠	١٠	١٠

((تدريب))

***وصل:**

٢ 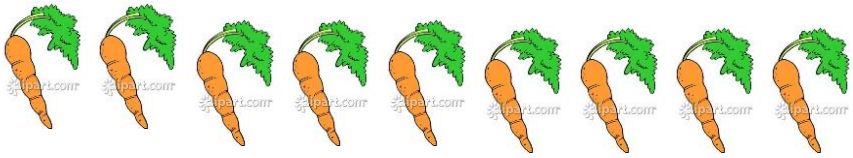

١٠ 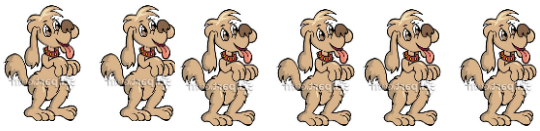

٤ 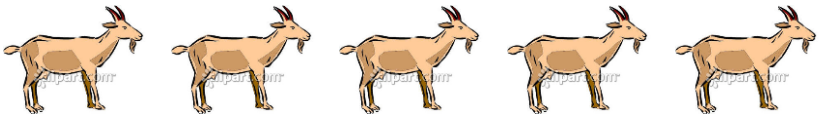

٩ 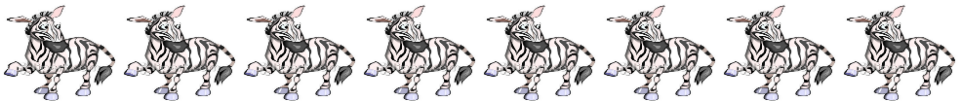

٦ 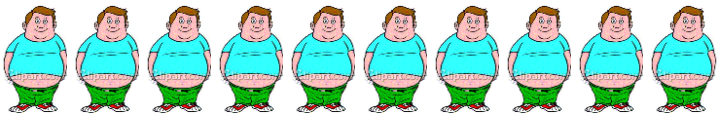

٥ 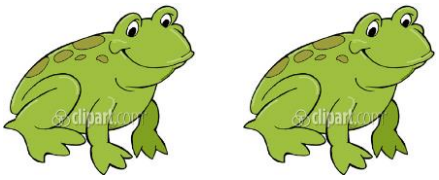

٨ 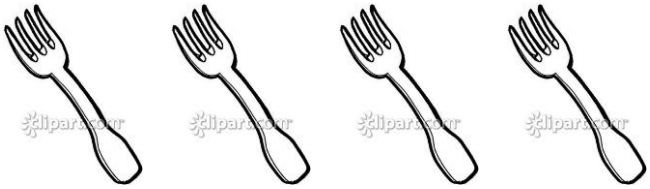

اعداد/ أميرة طنطاوى

*أكمل:

	٢			

١			٤			

٢			٥		

٣			٦		

٥		٧		

اعداد/ أميرة طنطاوى

*عد وأكتب الرقم:

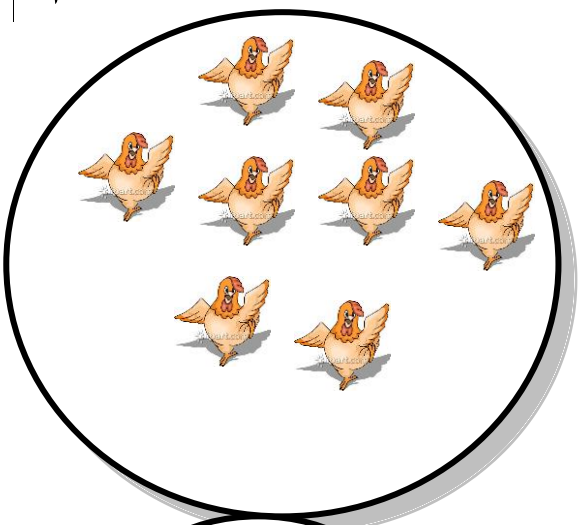

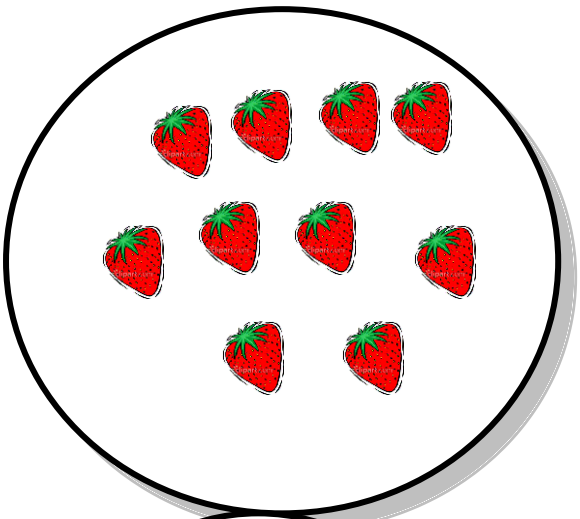

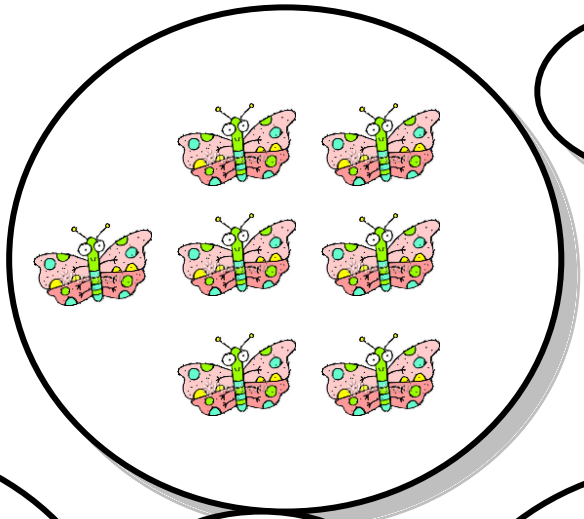

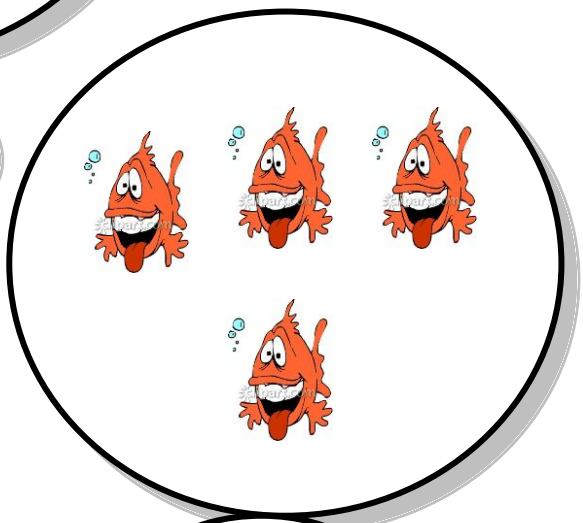

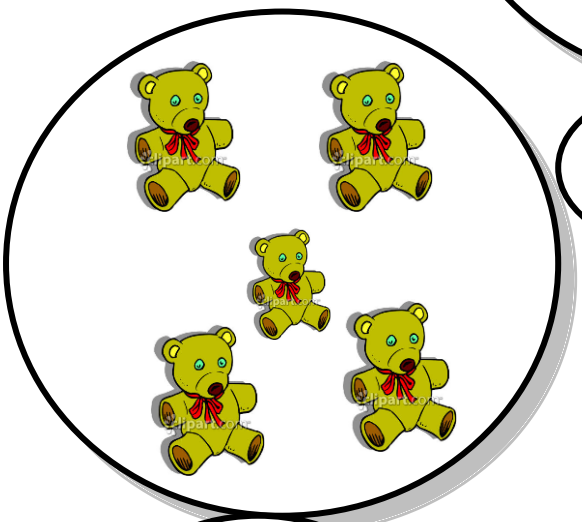

اعداد/ أميرة طنطاوى

*أكتب الرقم الذي يلي هذا الرقم:

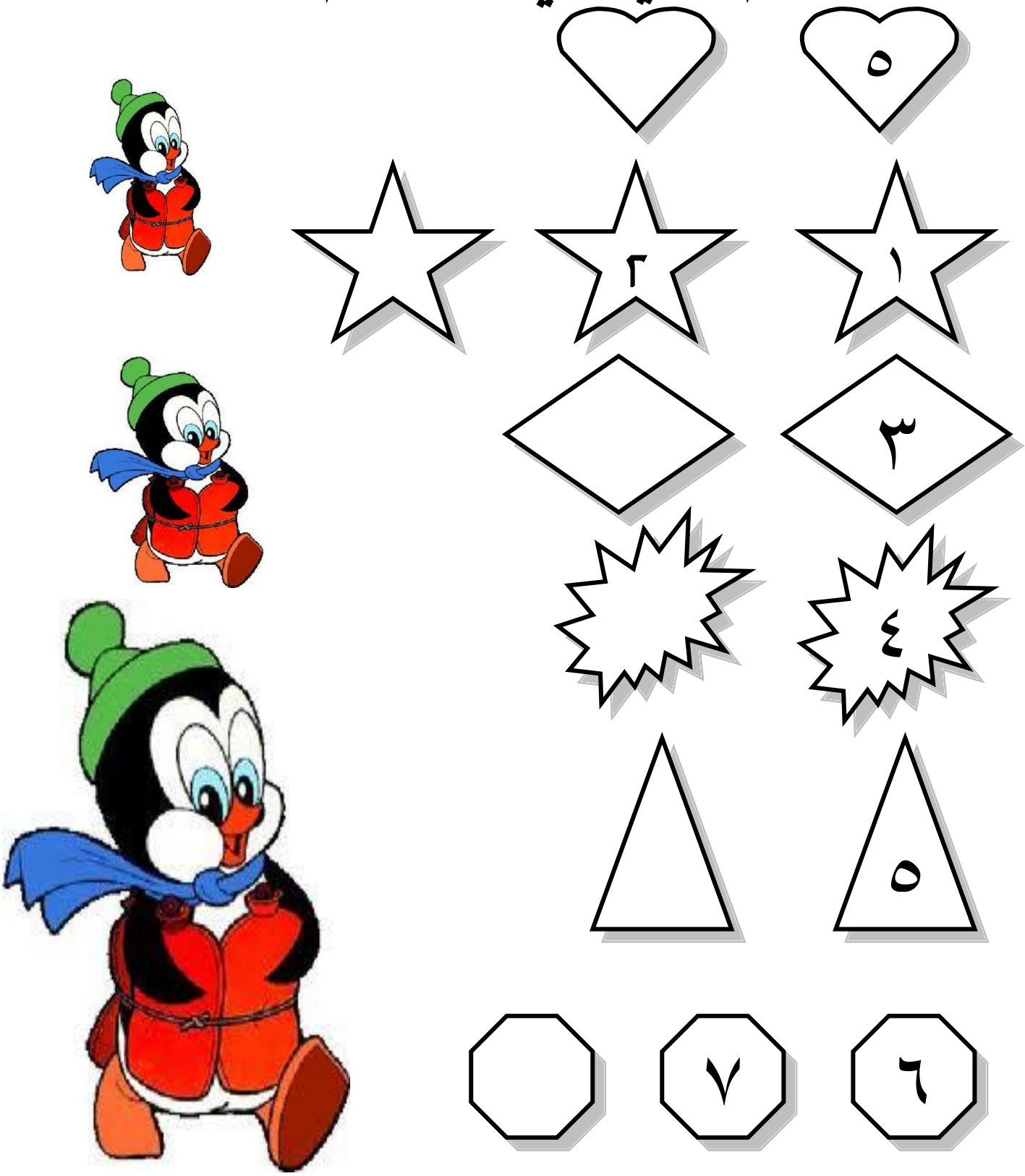

اعداد/ أميرة طنطاوى

*أكمل:

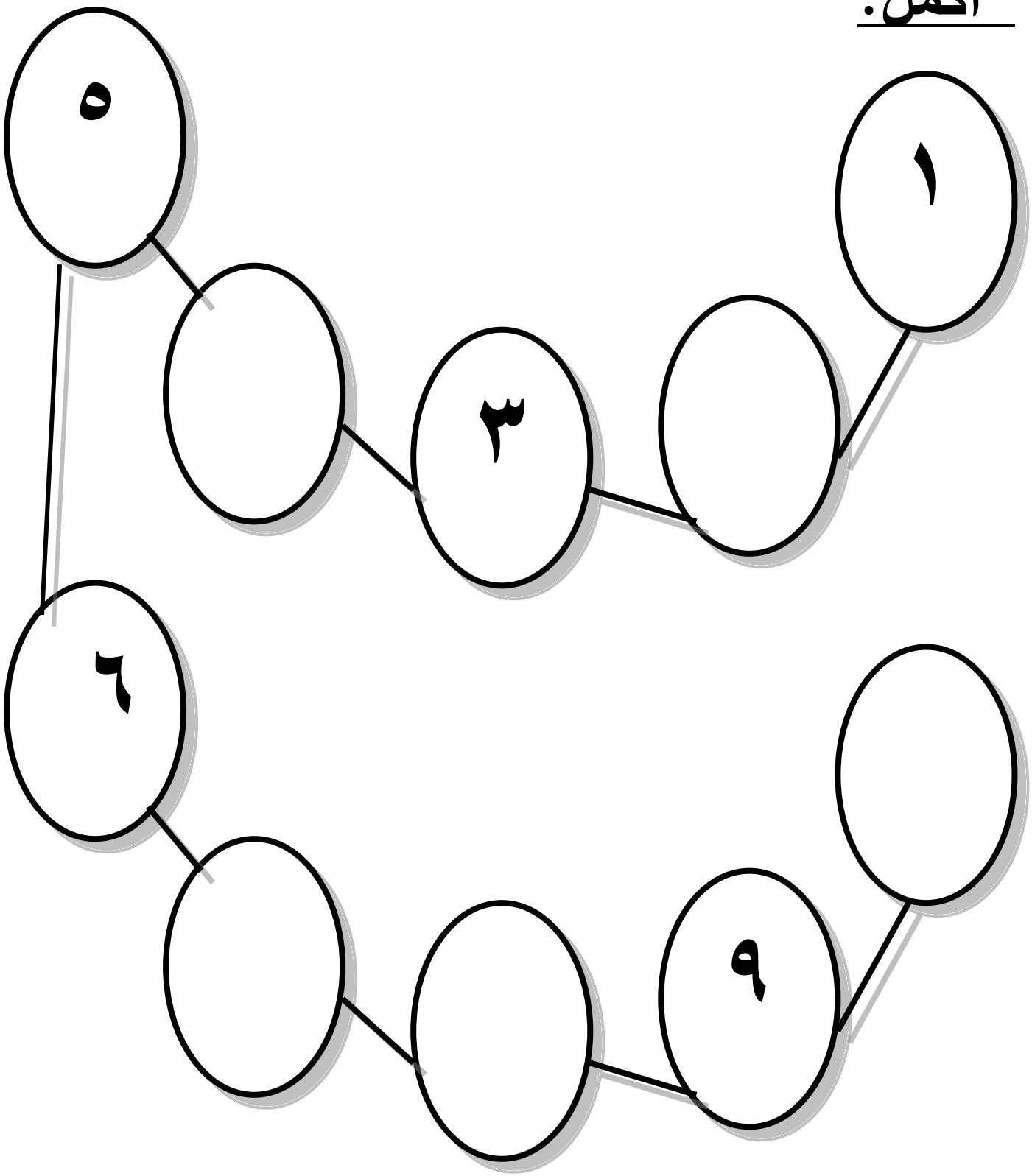

*أكمل:

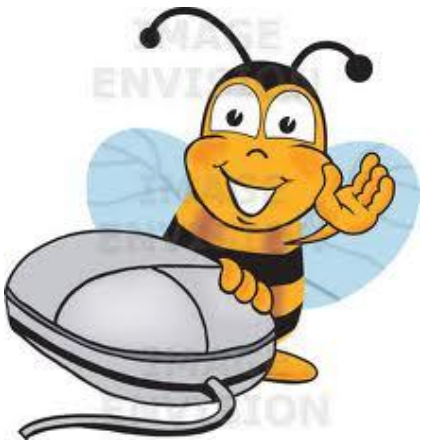

٥		٧		٩	

*أكمل:

		٨				٤		١

اعداد/ أميرة طنطاوى

*عد واكتب الرقم:

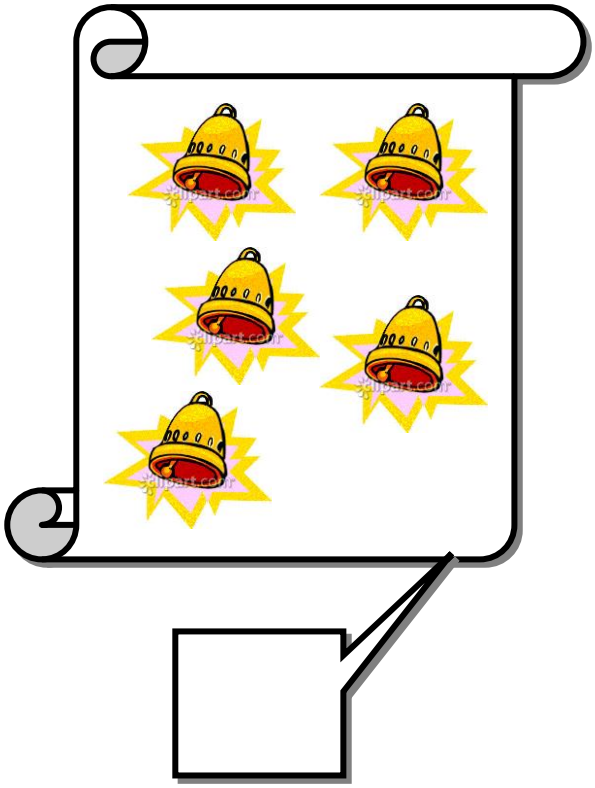

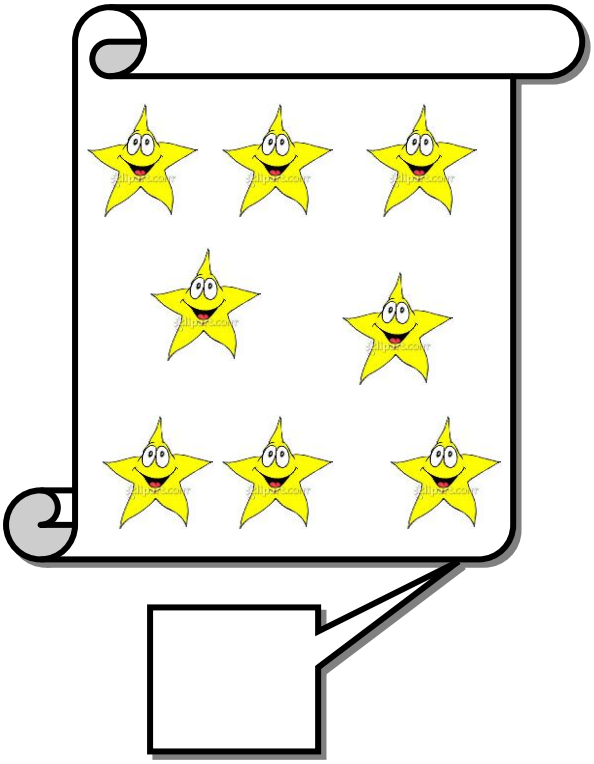

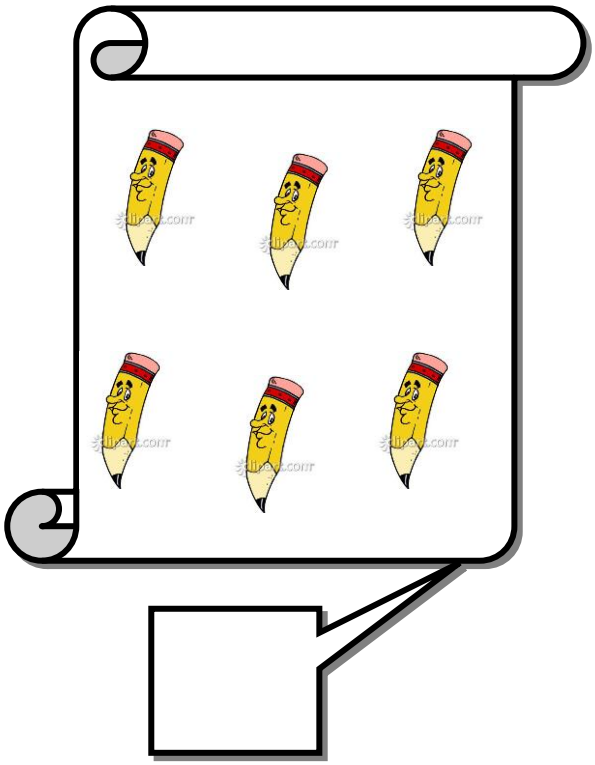

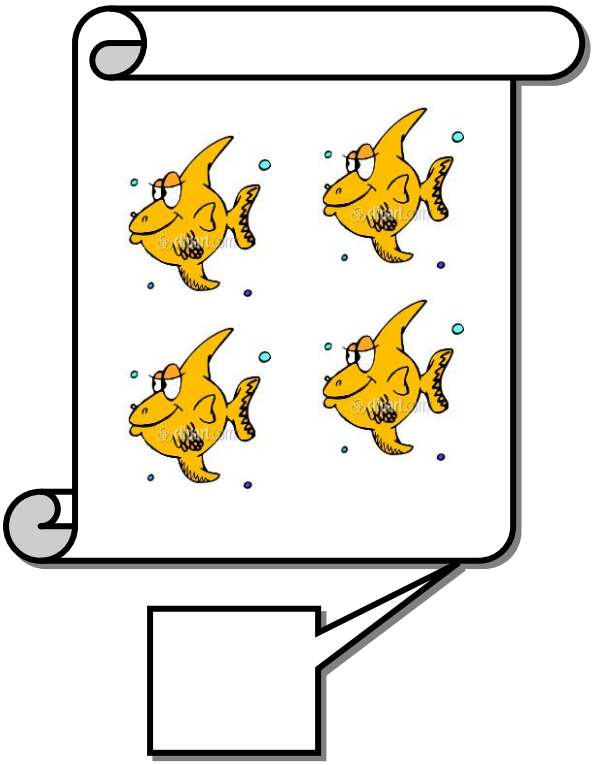

اعداد/ أميرة طنطاوى

*عد واكتب الرقم:

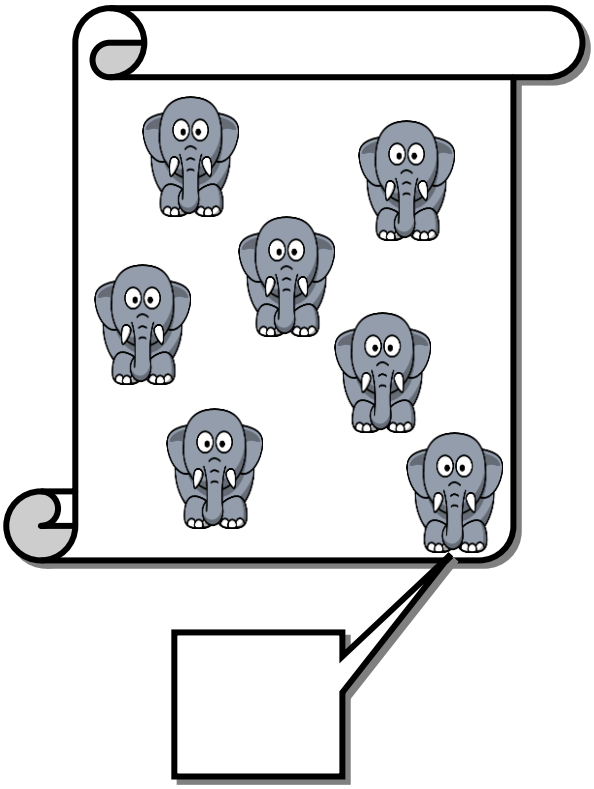

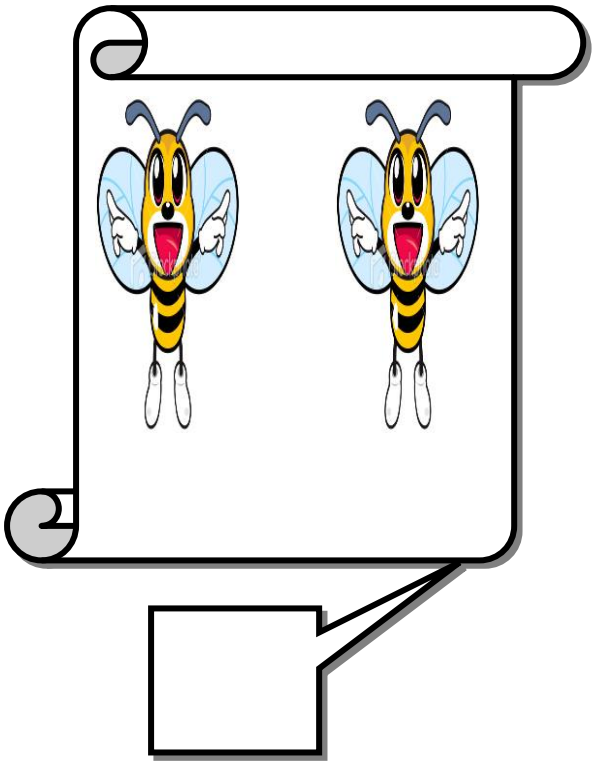

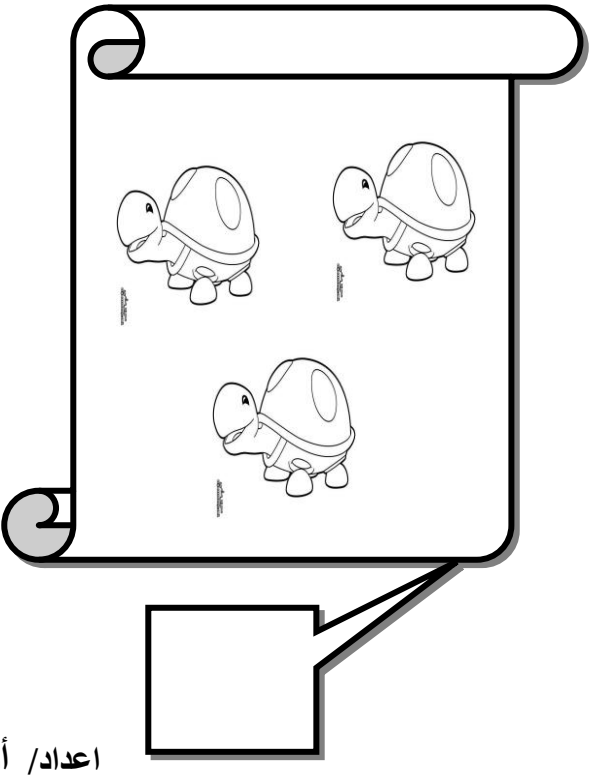

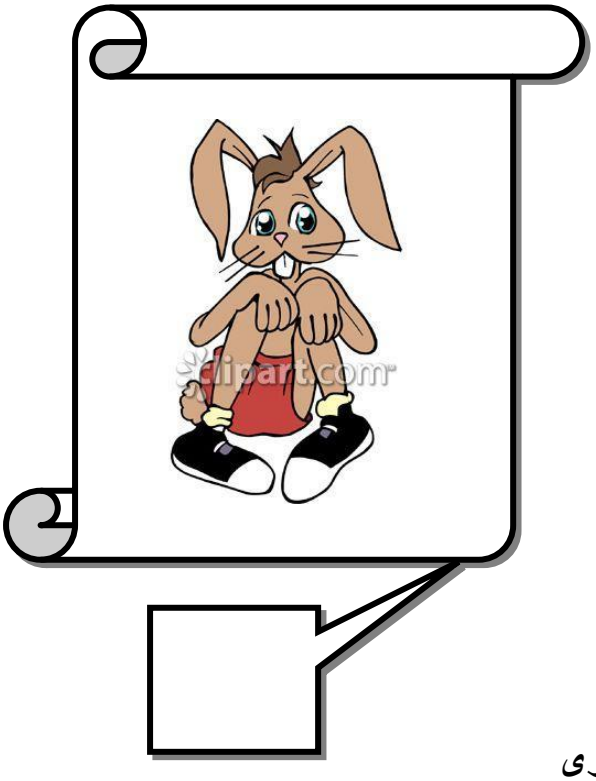

اعداد/ أميرة طنطاوى

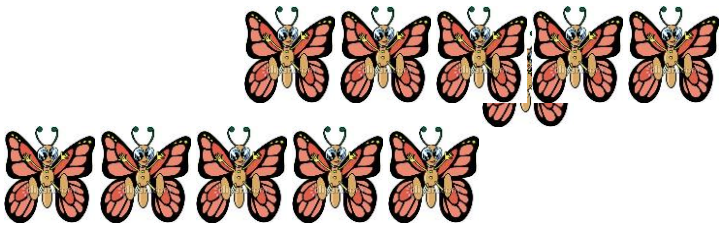

رقم (١١):

١١	١١	١١

اعداد/ أميرة طنطاوى

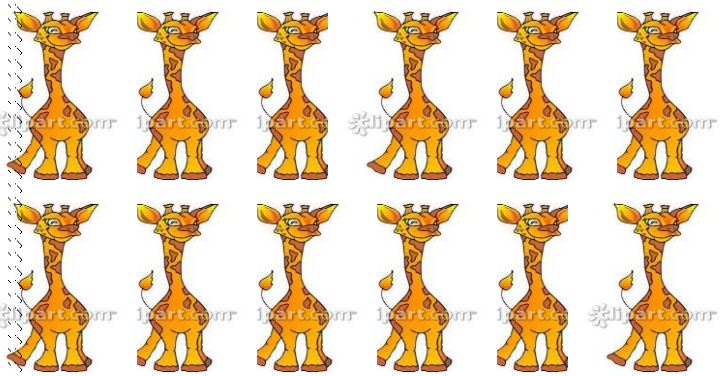

*رقم (١٢):

١٢	١٢	١٢

اعداد/ أميرة طنطاوى

*أكمل:

		٤			١
	١١			٨	

*أكمل:

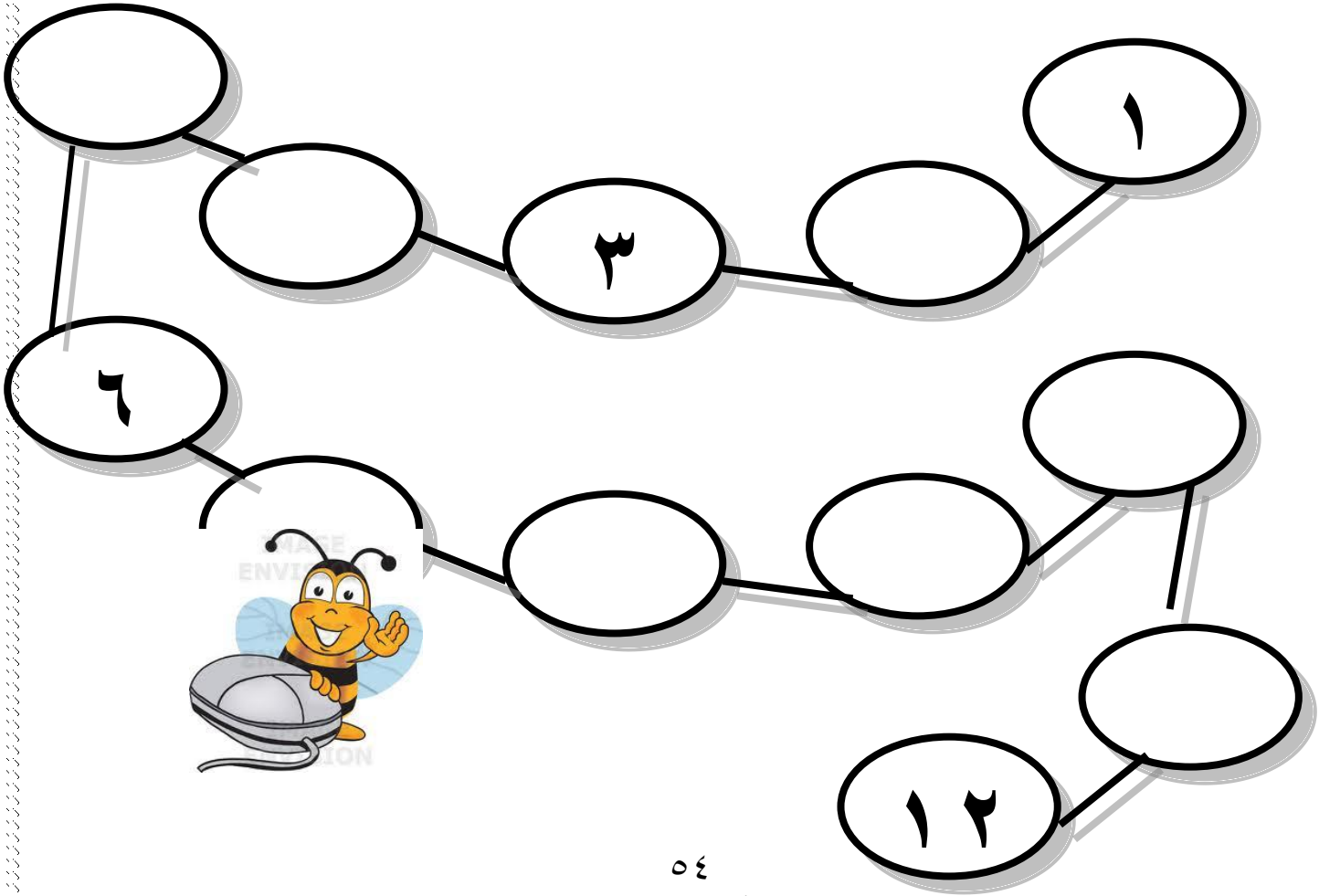

اعداد/ أميرة طنطاوى

*وصل:

١٠

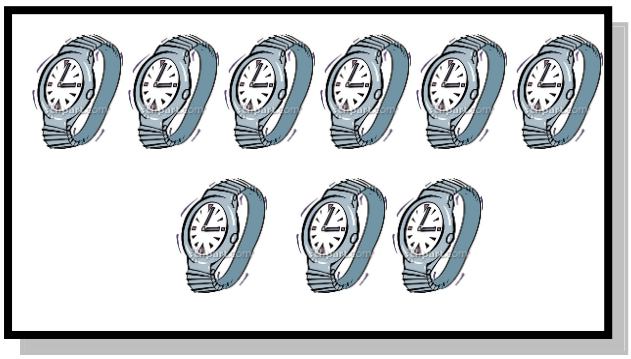

١١

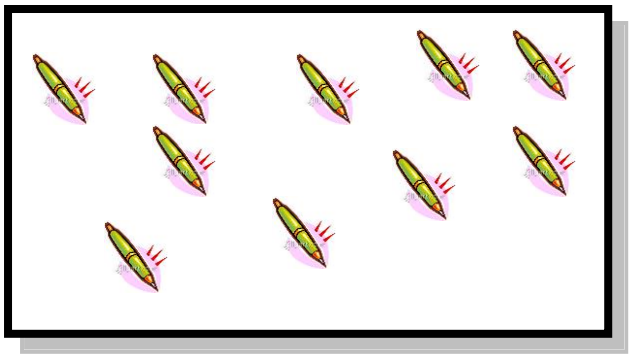

١٢

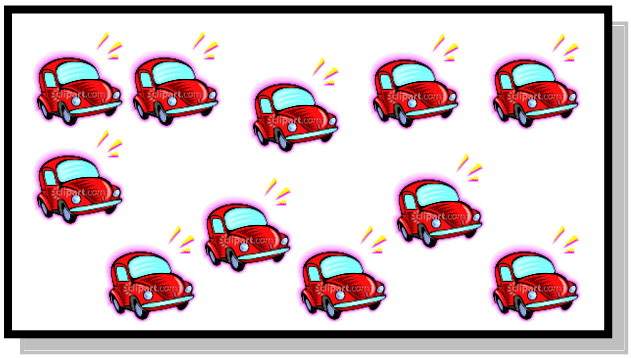

٩

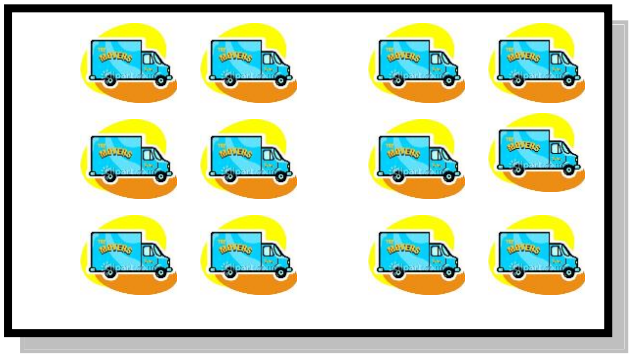

اعداد/ أميرة طنطاوى

*أكتب الرقم الذي يلي هذا الرقم:

٨	
٩	
١٠	
١١	

اعداد/ أميرة طنطاوى

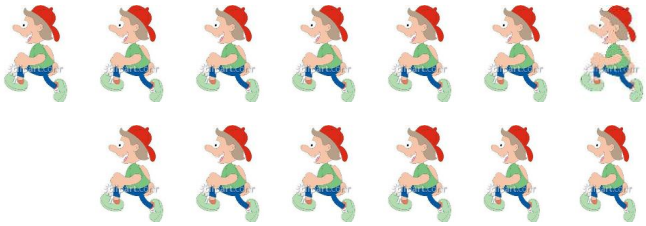

*رقم (١٣):

١٣	١٣	١٣

اعداد/ أميرة طنطاوى

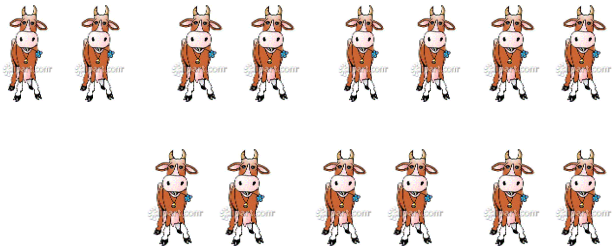

*رقم (١٤):

١٤	١٤	١٤

اعداد/ أميرة طنطاوى

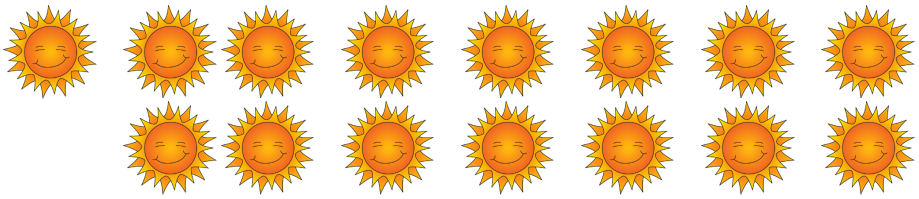

*رقم (١٥):

١٥	١٥	١٥

اعداد/ أميرة طنطاوى

*أكمل:

	٢			
٦				
	١٢			

*عد واكتب الرقم:

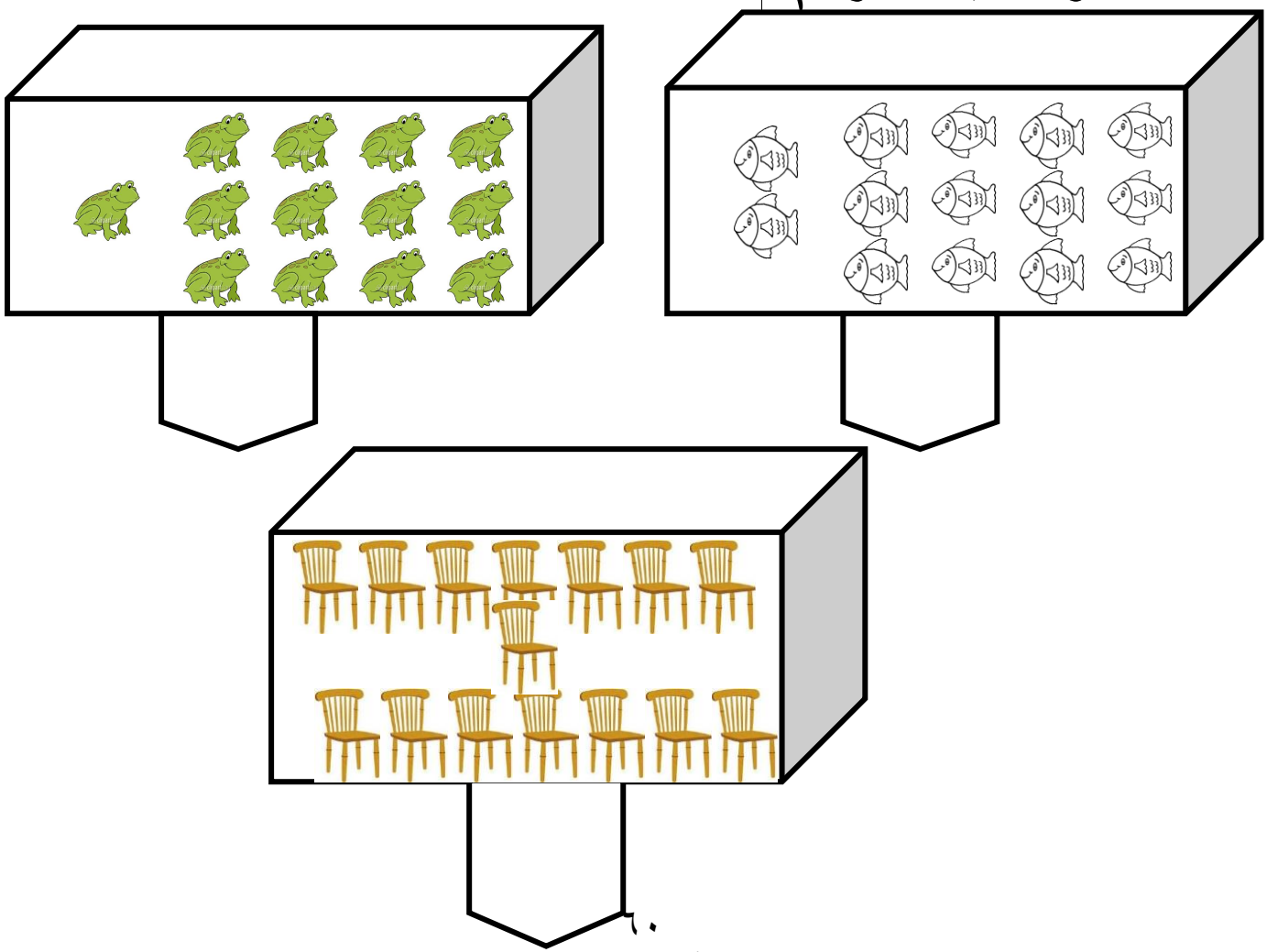

اعداد/ أميرة طنطاوى

*اختار مما بين الاقواس:

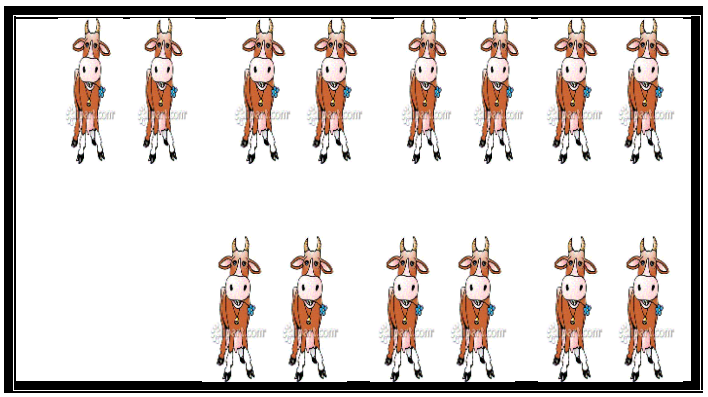

(١٤- ١٥ – ١٣)

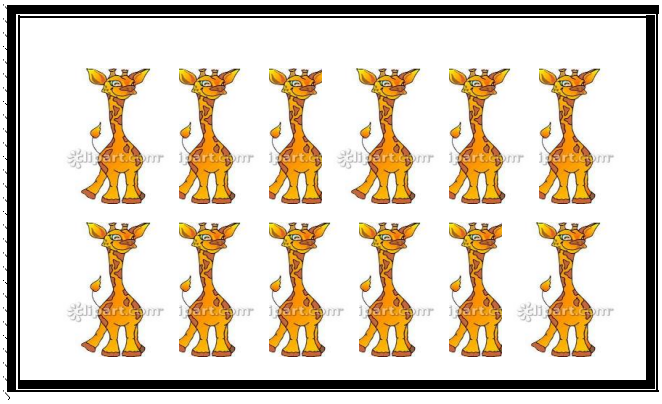

(١٣ – ١٢ – ١٤)

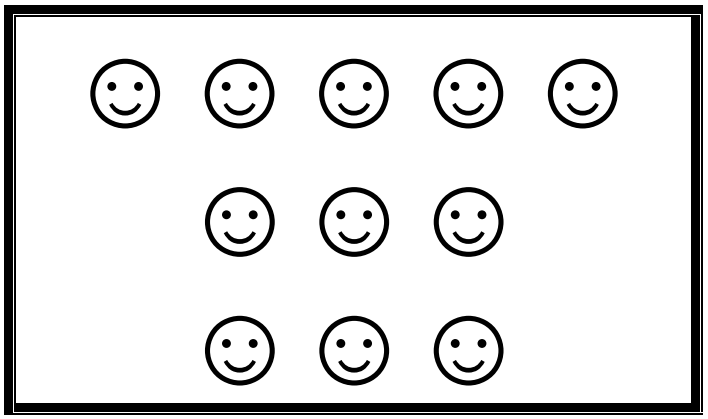

(١١ – ١٢ – ١٣)

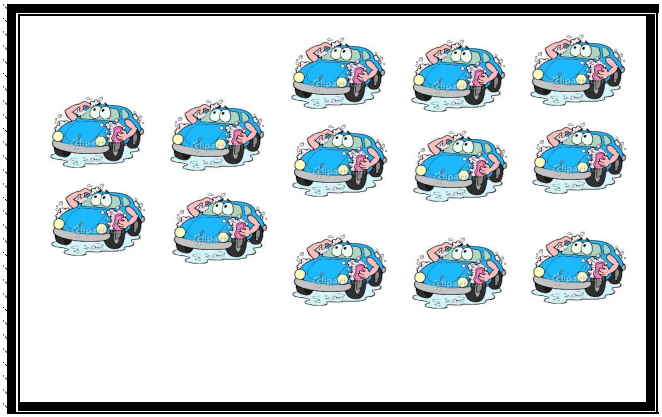

(١٣ – ١٢ – ١٤)

اعداد/ أميرة طنطاوى

*أكمل:

١

*أكمل:

١١

*أكمل:

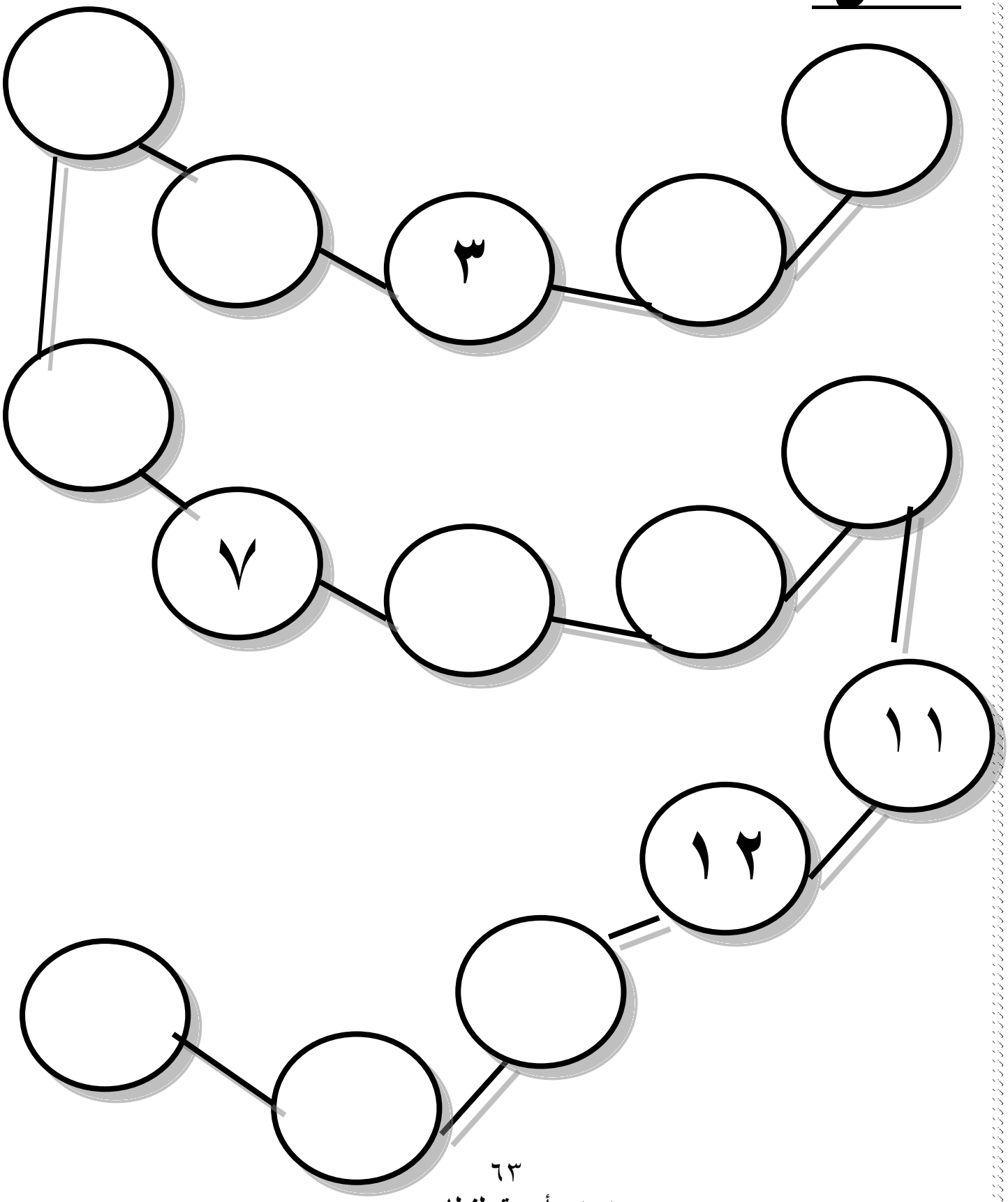

اعداد/ أميرة طنطاوى

نموذج امتحان (١)

*أكمل:

١			٤			

*عد واكتب الرقم:

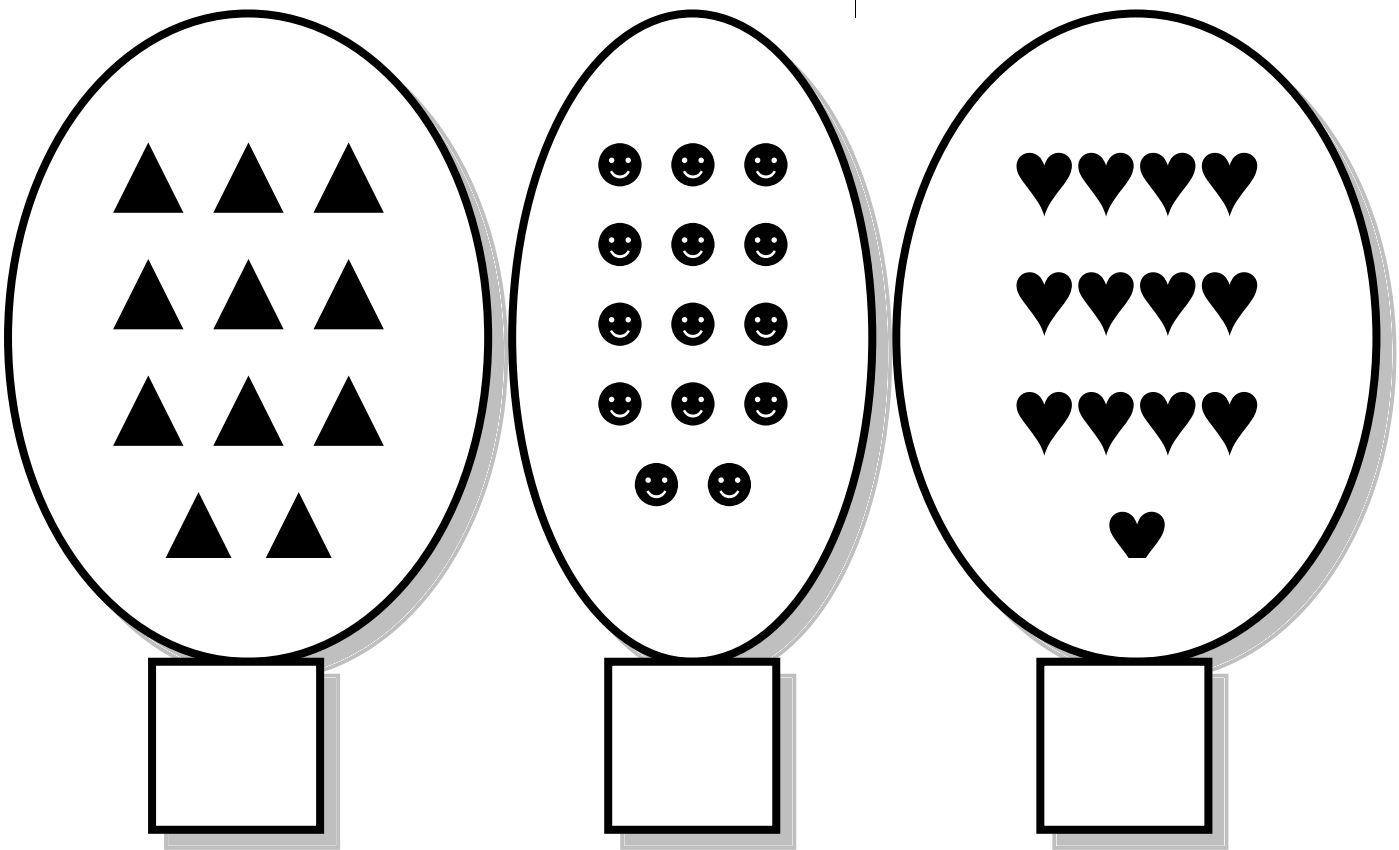

اعداد/ أميرة طنطاوى

*اكتب الرقم الذي يلي هذا الرقم:

٥	
٧	

*وصل:

٩

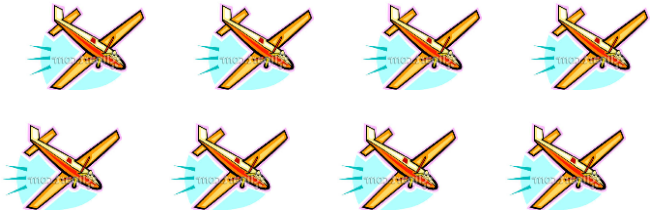

٨

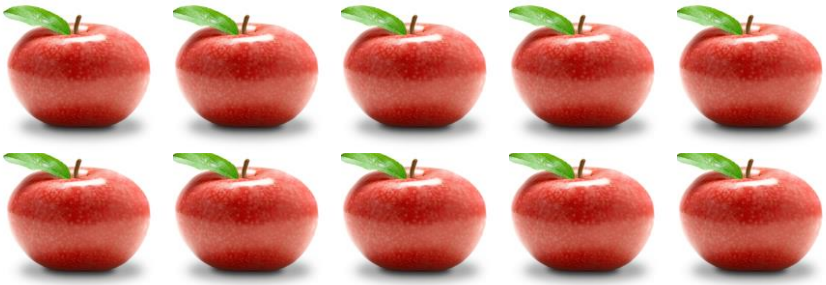

١٠

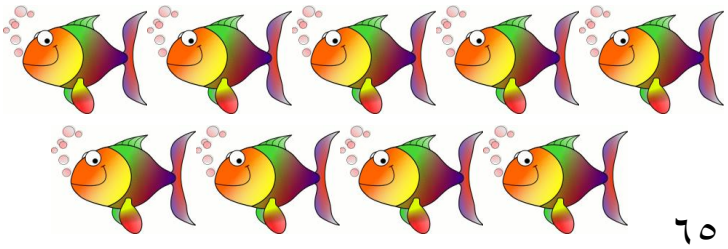

اعداد/ أميرة طنطاوى

نموذج امتحان (٢)

*أكمـل:

٦					

*اختار مما بين الاقواس:

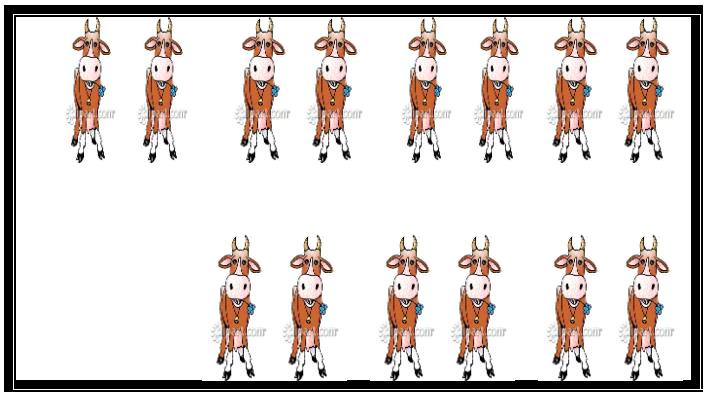

(١٤- ١٥ – ١٣)

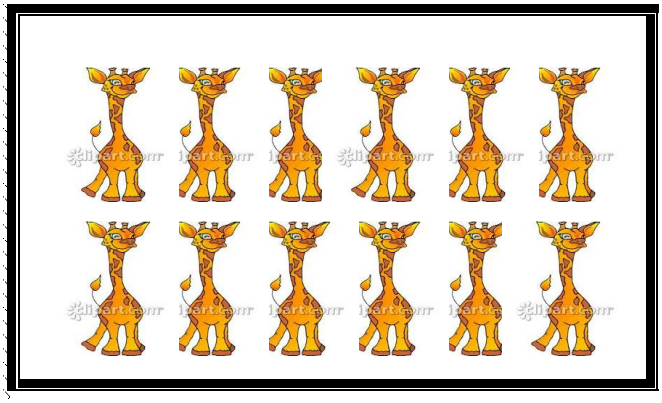

(١٣ – ١٢ – ١٤)

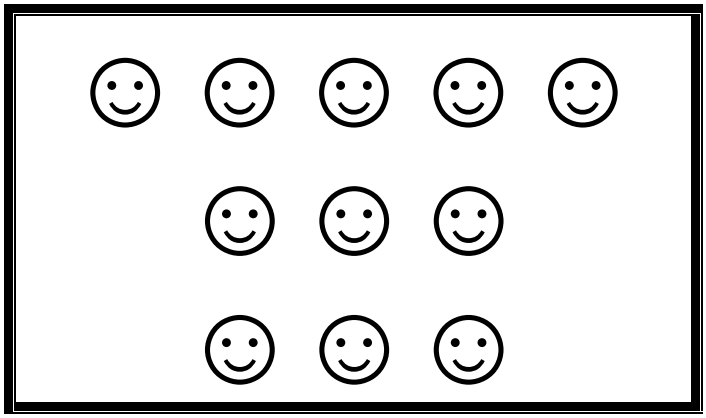

(١١ – ١٢ – ١٣)

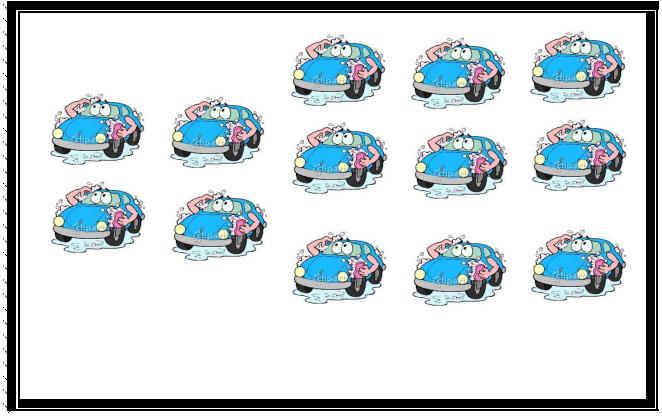

(١٣ – ١٢ – ١٤)

اعداد/ أميرة طنطاوى

*وصـــل:

١٣

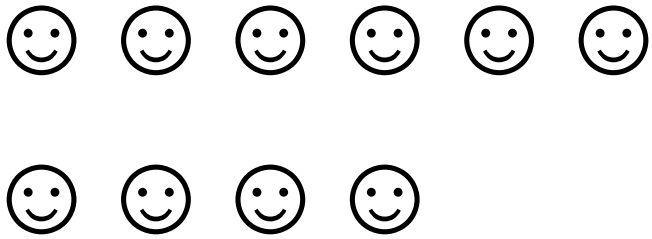

١٠

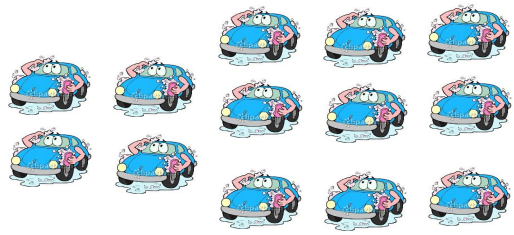

١٢

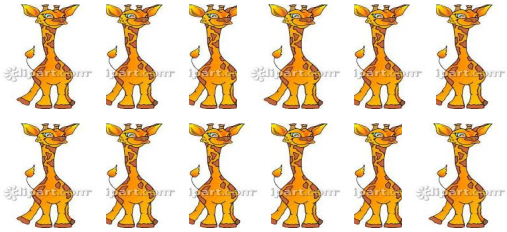

*أكتب الرقم الذي يلي هذا الرقم:

١٠	
١٢	

اعداد/ أميرة طنطاوى

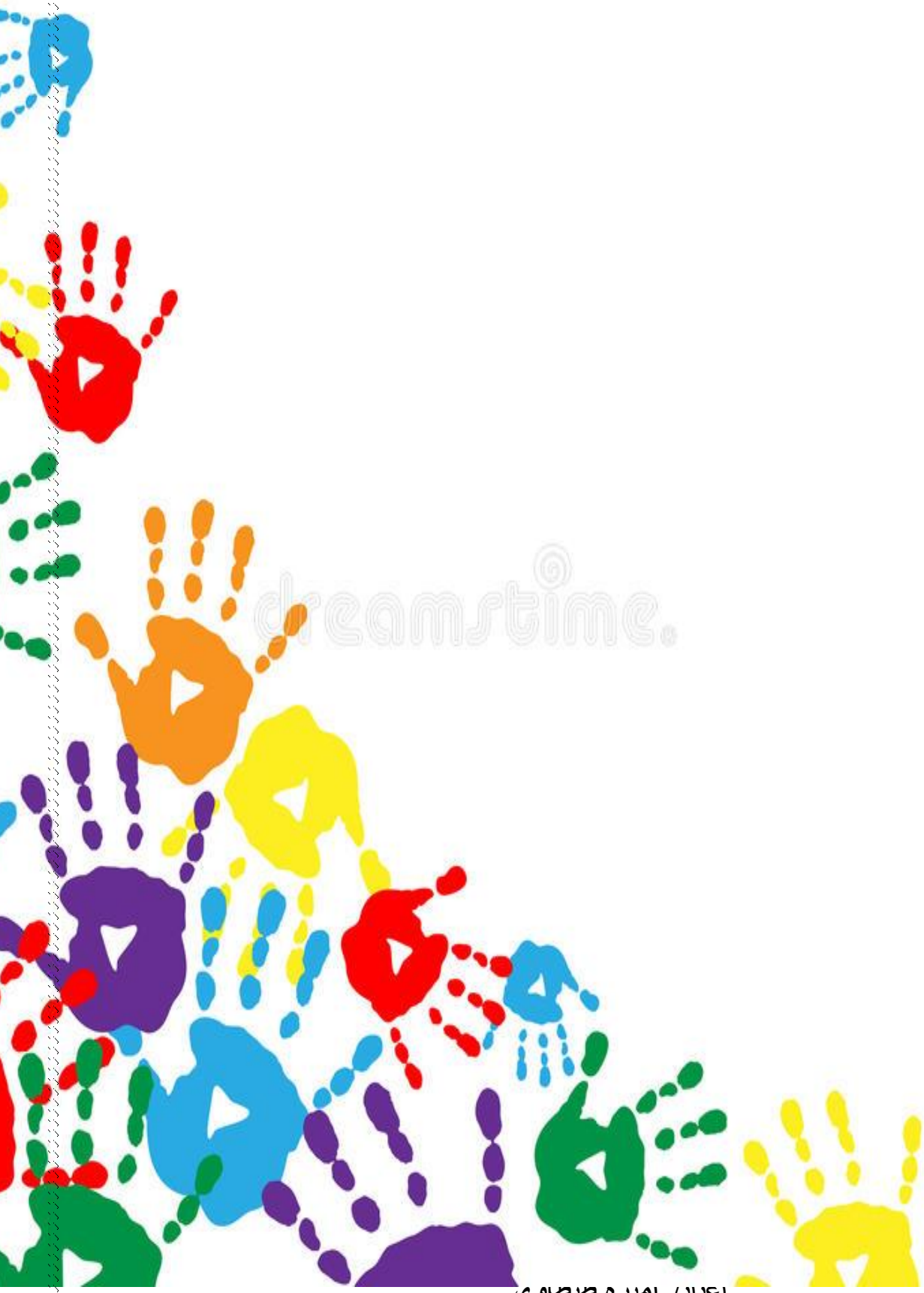
dreamstime